Mit Teste-dich-Seiten

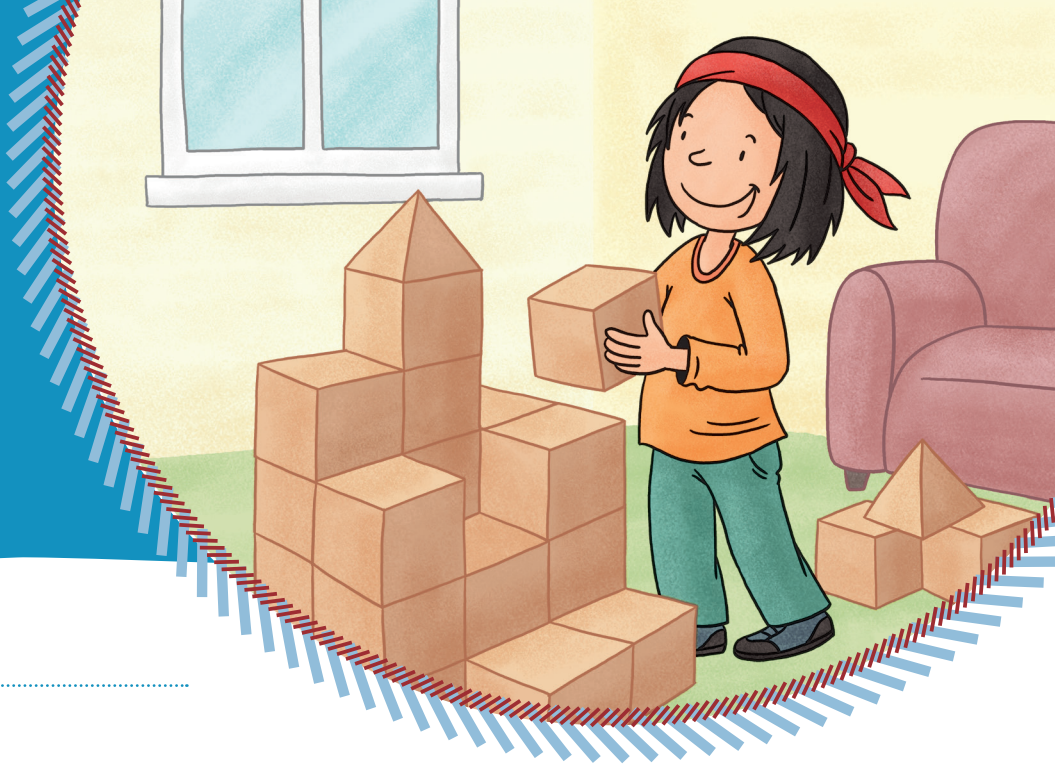

Mein Anoki-Übungsheft: .....

Geometrie 1/2

Mathematik

Lösungen

Klett

So lernst du mit dem Anoki-Übungsheft

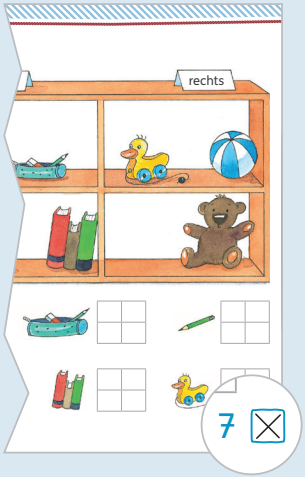

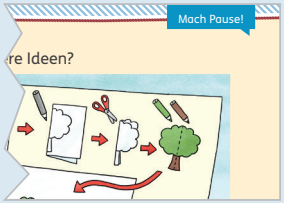

Übungsseiten

Deine Lehrerin/
dein Lehrer kreuzt an,
was du bearbeiten sollst.

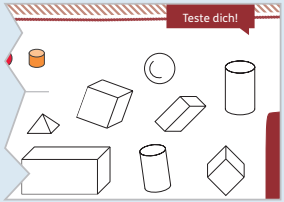

Mach-Pause-Seiten
Hier kannst du knobeln,
malen oder rätseln.

Teste-dich-Seiten
Hier kannst du dein
Wissen testen.

Für **weitere Informationen** zu den Anoki-Übungsheften den QR-Code scannen oder **5f5m29** auf www.klett.de eingeben.

Für **Lösungen** zu diesem Anoki-Übungsheft den QR-Code scannen oder **53cp3y** auf www.klett.de eingeben.

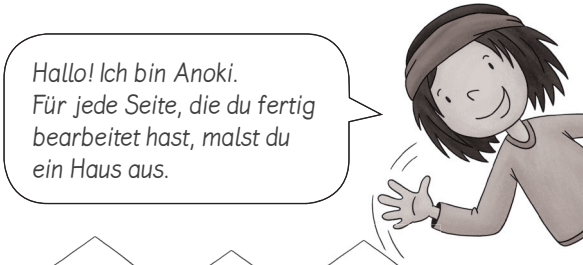

2 3 4 5 6 7

8 9 10 11 12 13 14 15 16

17 18 19 20 21 22 23 24 25 26

27 28 29 30 31 32 33 34 35

37 38 39 40 41 42 43 44 45

46 47 48 49 50 51 52 53 54

55 56 57 58 59 60 61 62 63 64

1

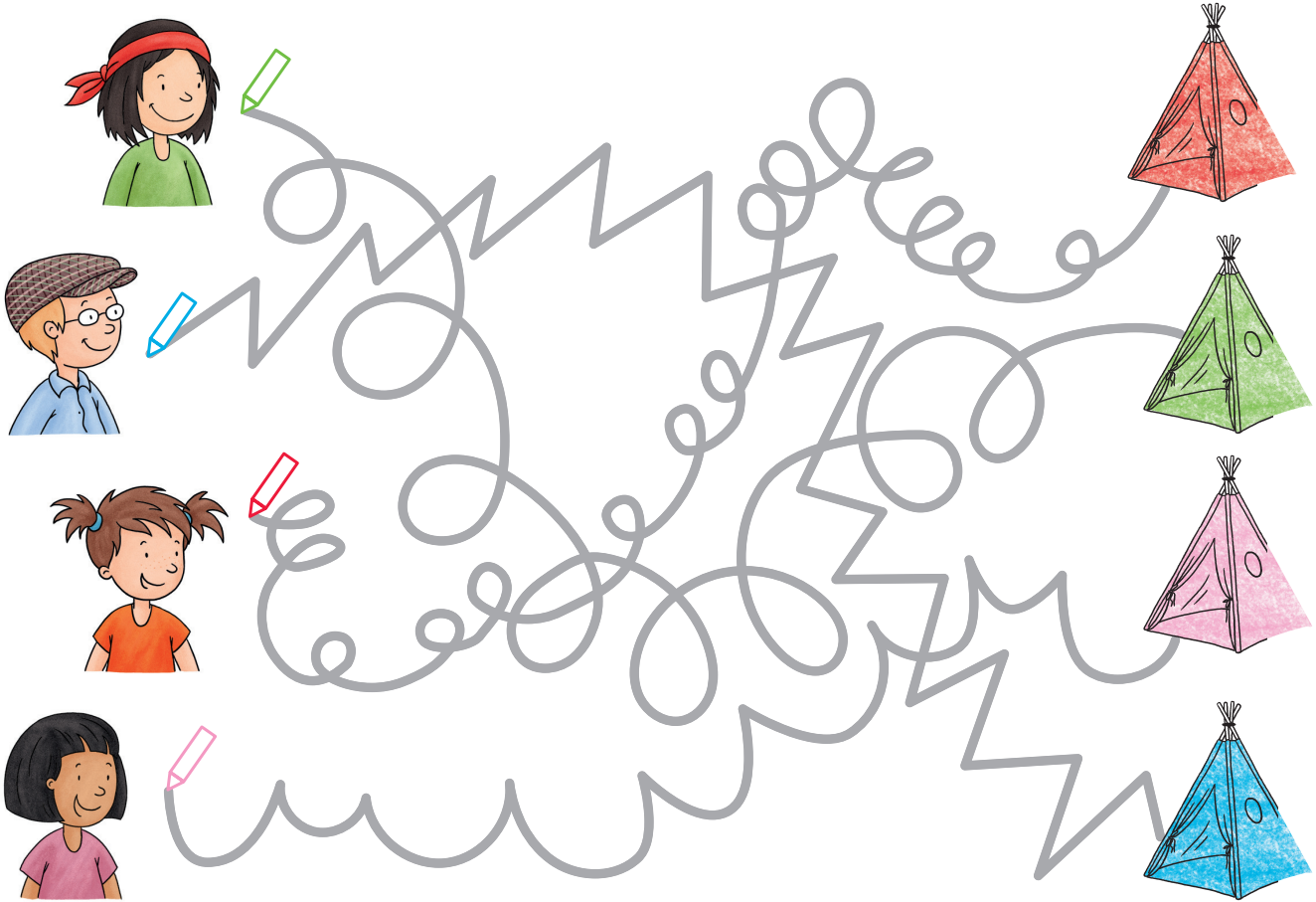

2

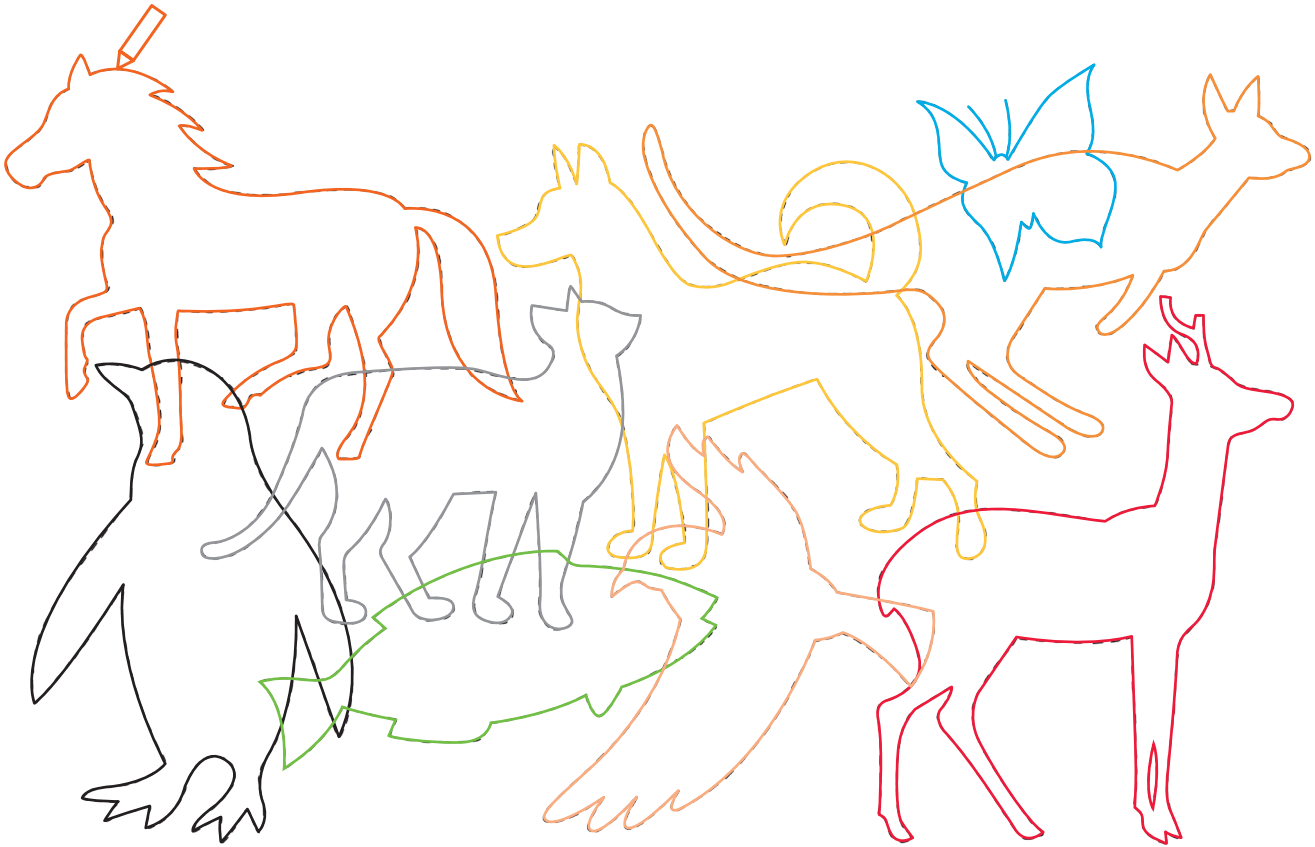

1 Male aus.

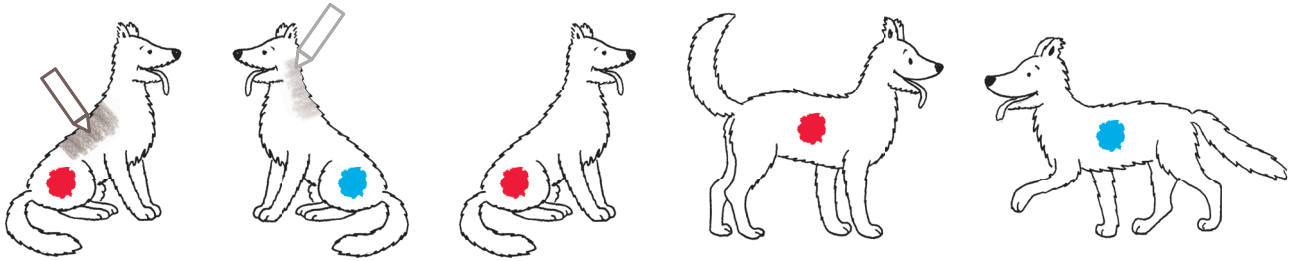

2

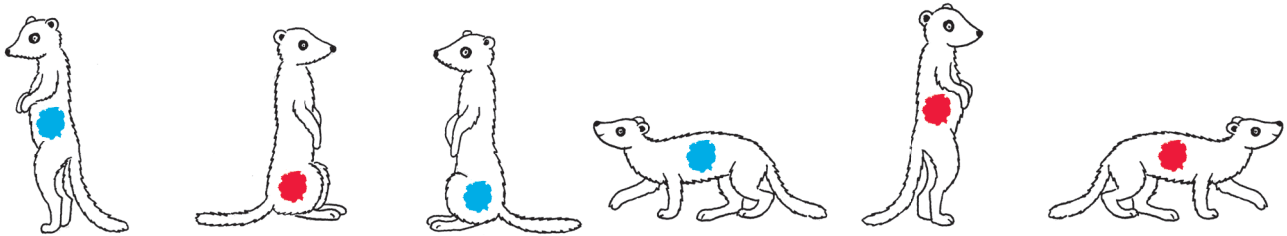

3

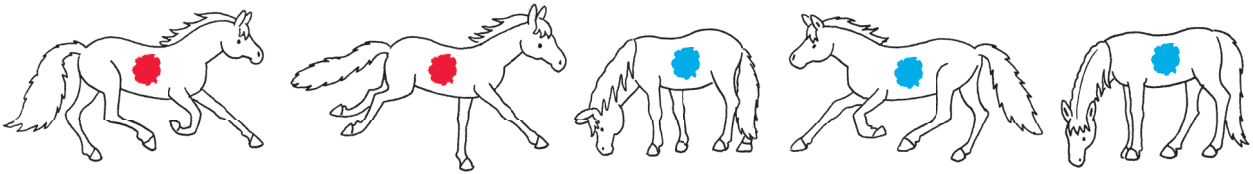

1

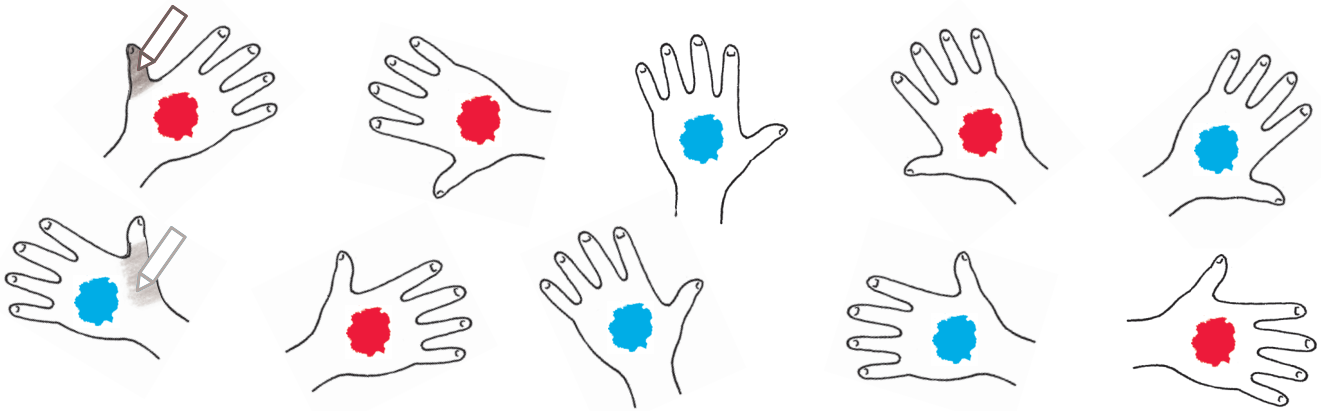

2

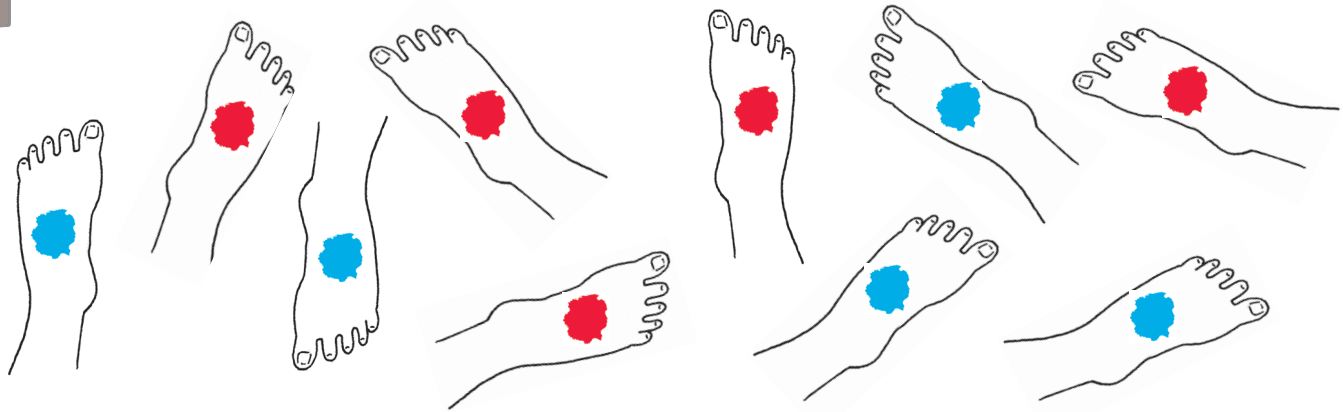

1 Übertrage.

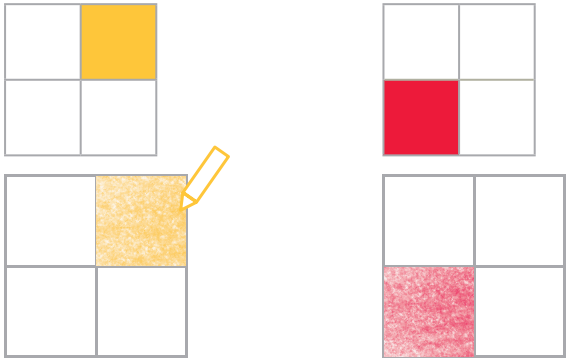

2

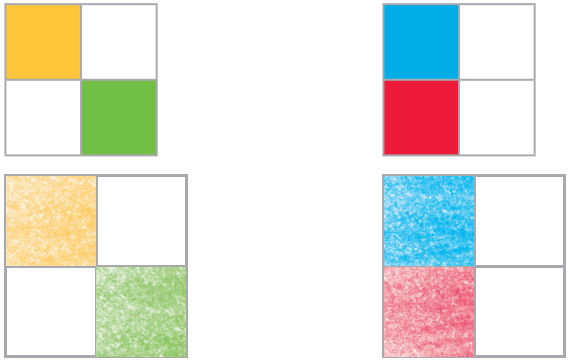

3

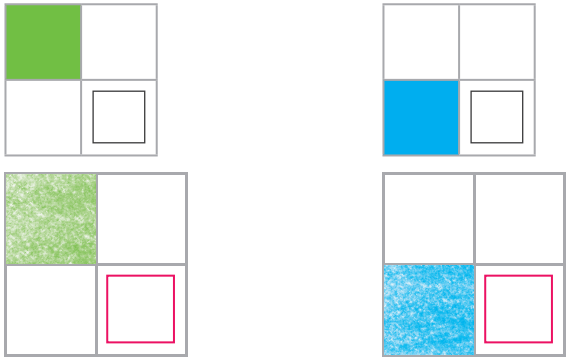

4

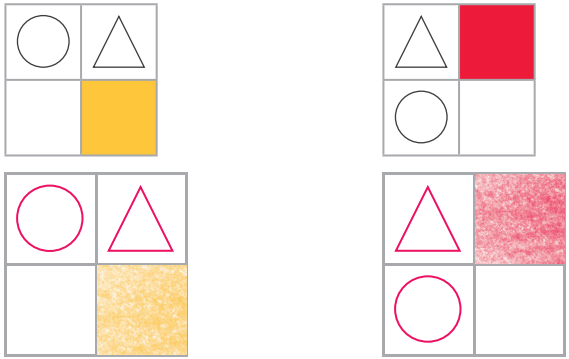

1

Was liegt an welcher Stelle?

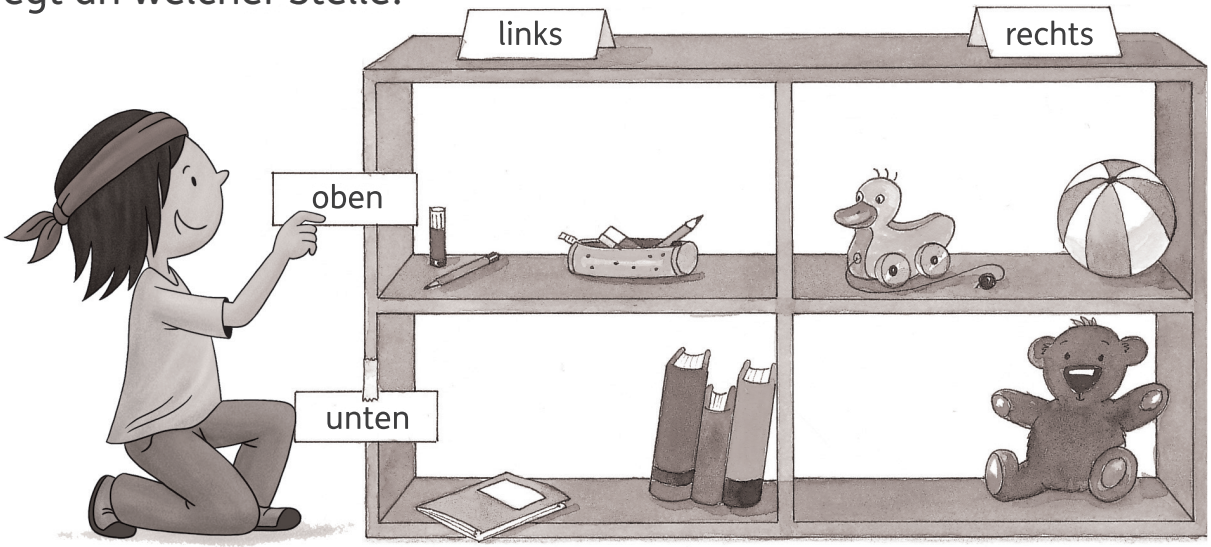

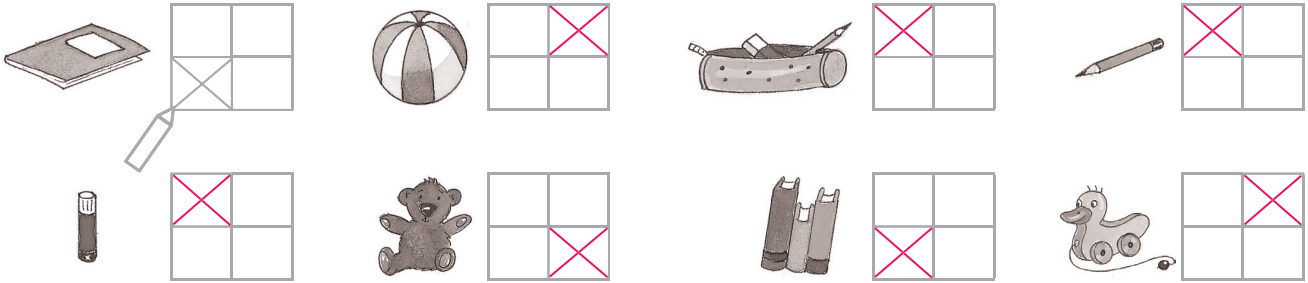

1

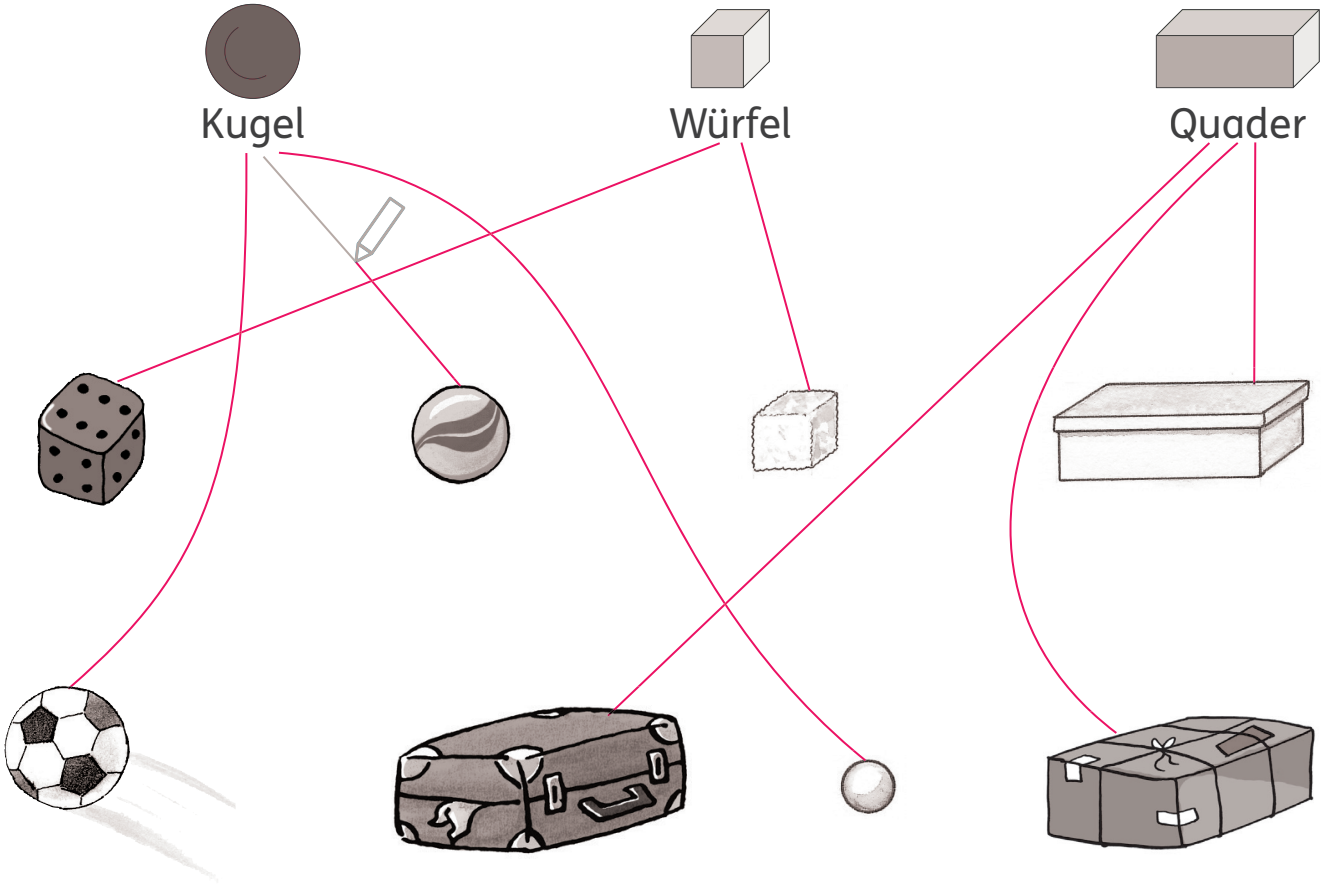

1 Male aus.

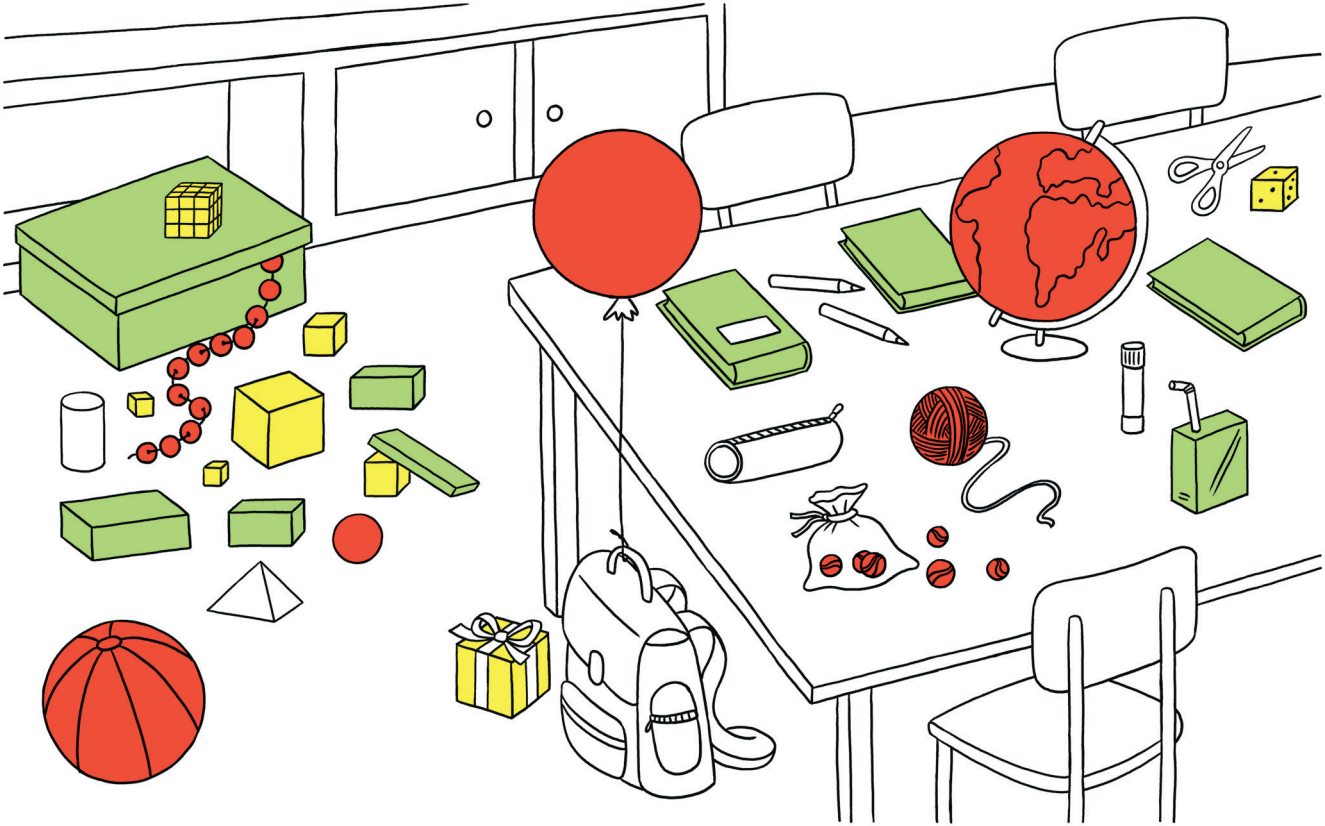

1 Male aus. Zähle.

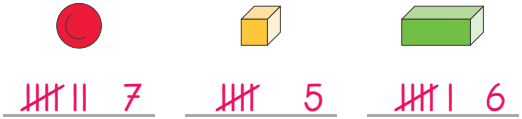

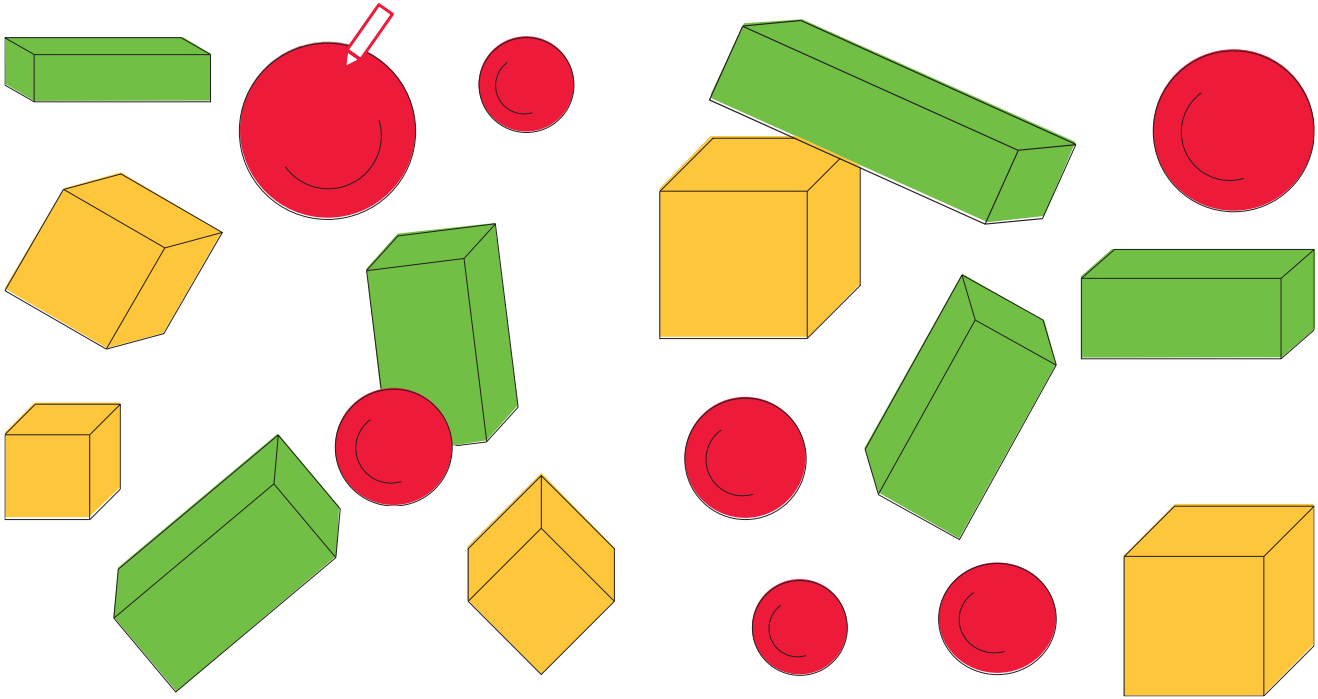

1 Male aus. Zähle.

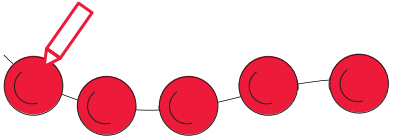

5

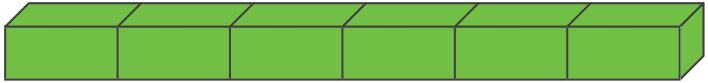

6

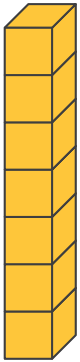

7

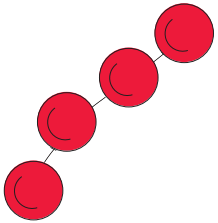

4

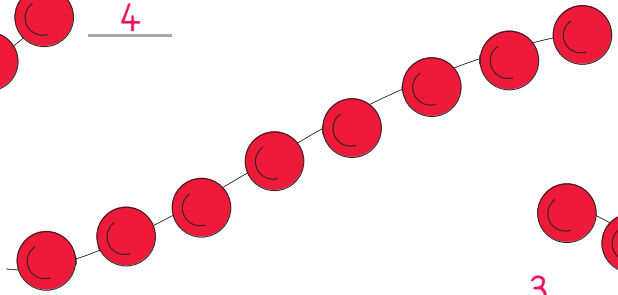

8

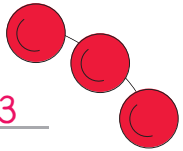

3

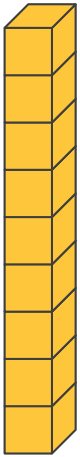

9

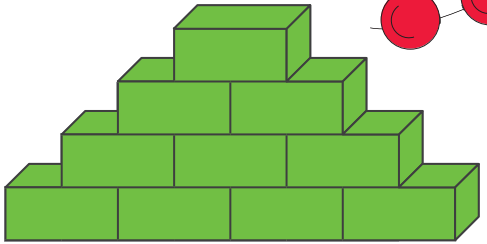

10

1 Wieviele Würfel sind es? Zähle. Baue nach.

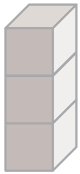

3

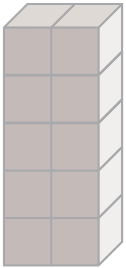

5 5

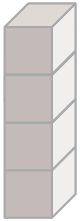

4

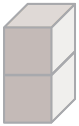

2

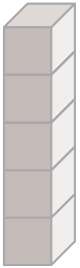

5

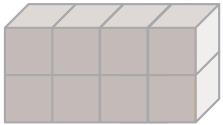

2 2 2 2

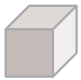

1

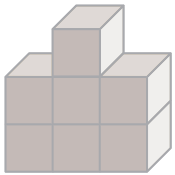

2 3 2

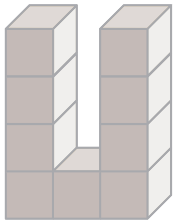

4 1 4

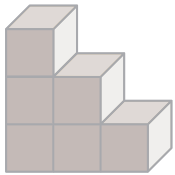

2 2 1

1 Welcher Bauplan passt? Verbinde.

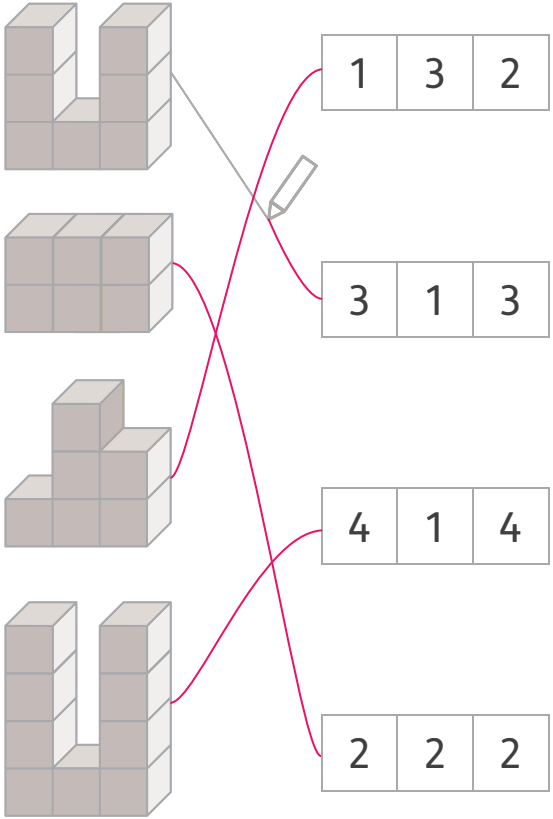

2

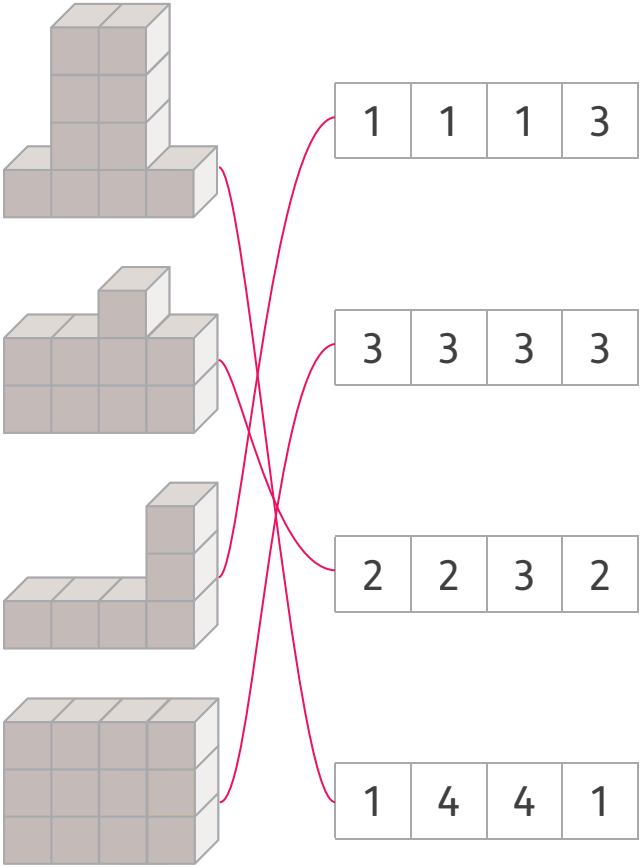

1 Male aus.

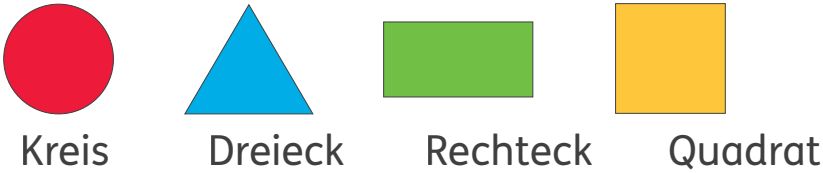

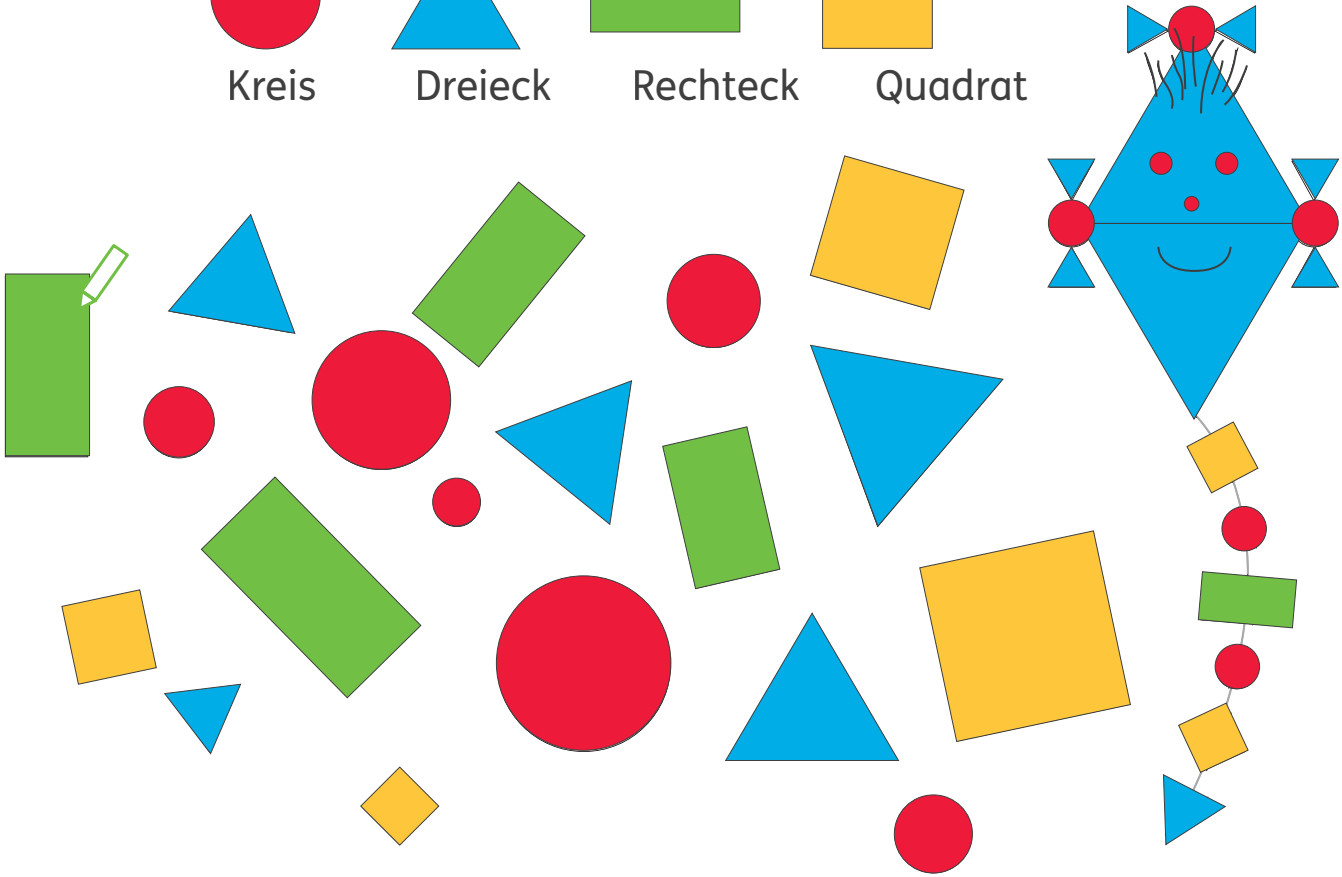

1 Zeichne.

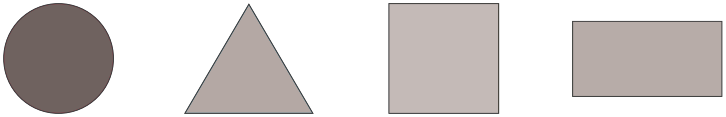

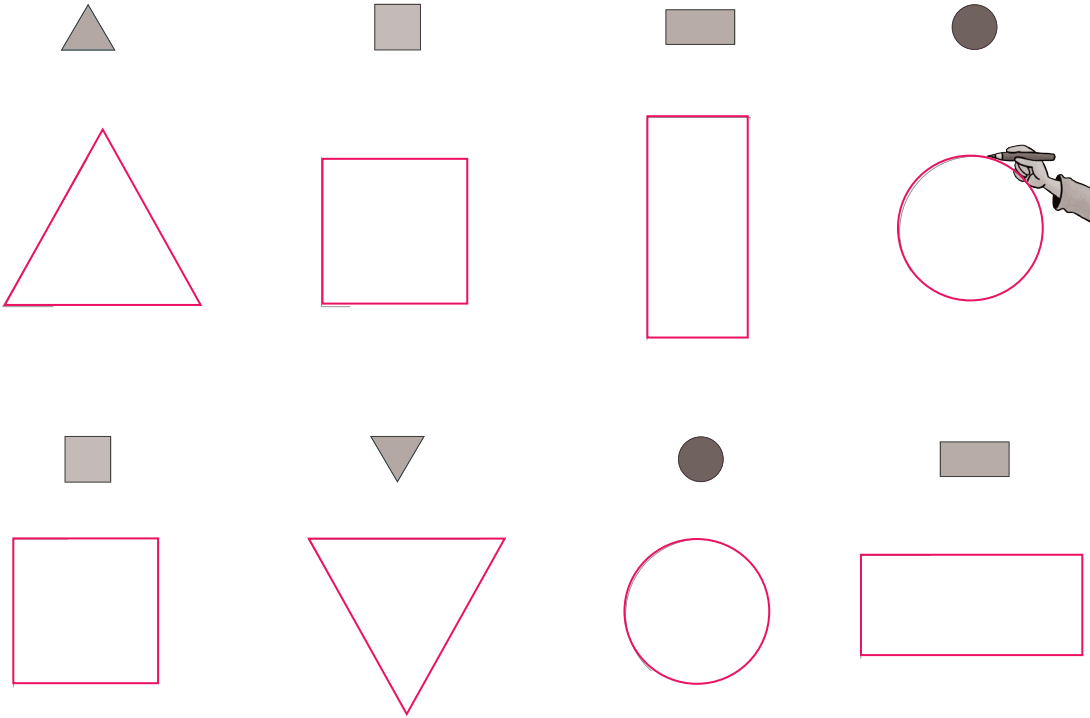

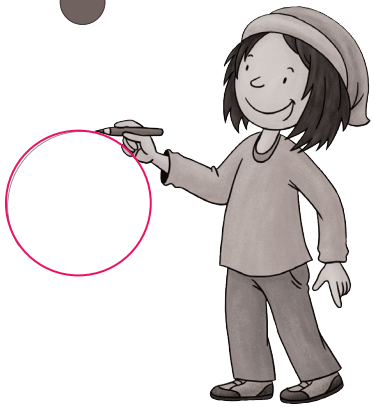

1 Male aus. Zähle.

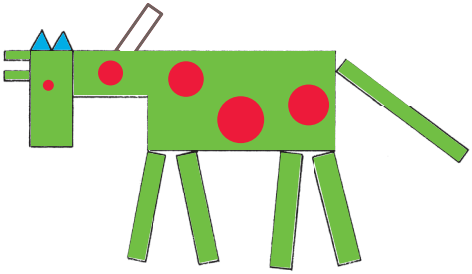

●	▲	■	▬
5	2	0	10

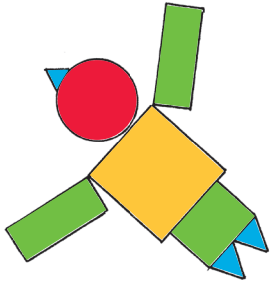

●	▲	■	▬
2	3	1	3

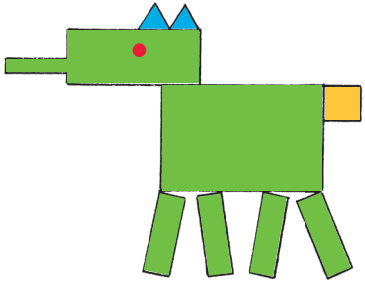

●	▲	■	▬
1	2	1	7

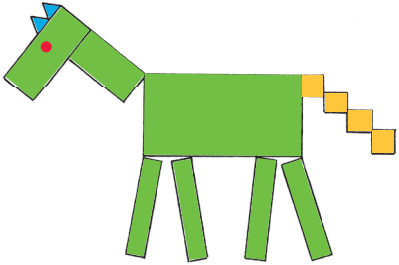

●	▲	■	▬
1	2	4	7

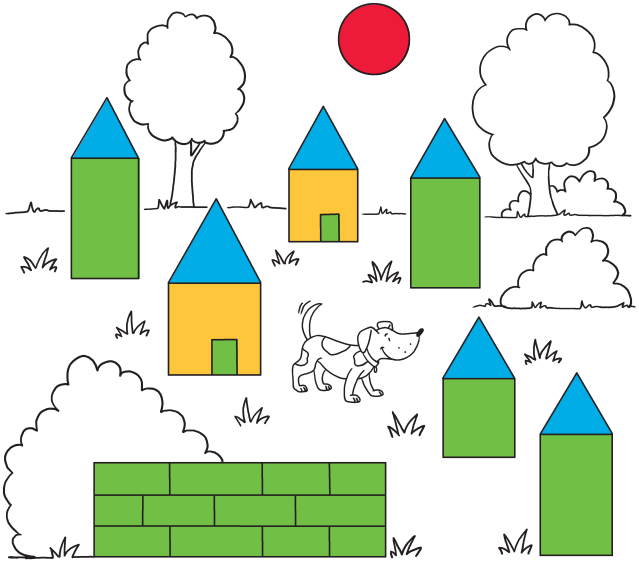

1 Male aus. Zähle.

●	▲	■	▬
1	6	2	18

2

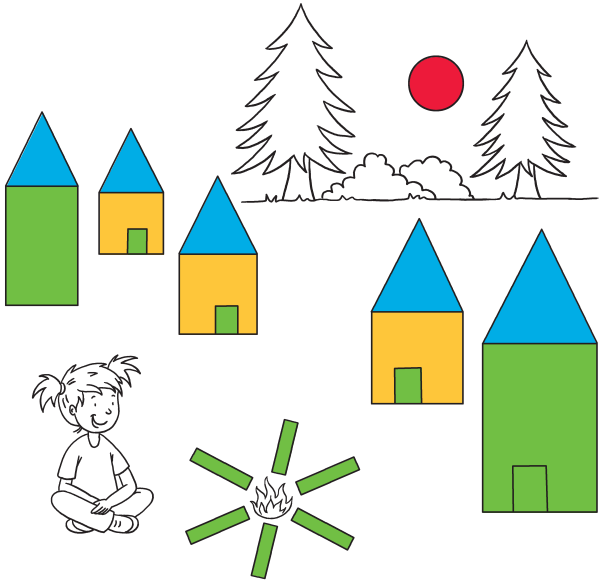

●	▲	■	▬
1	5	3	12

1 Setze fort.

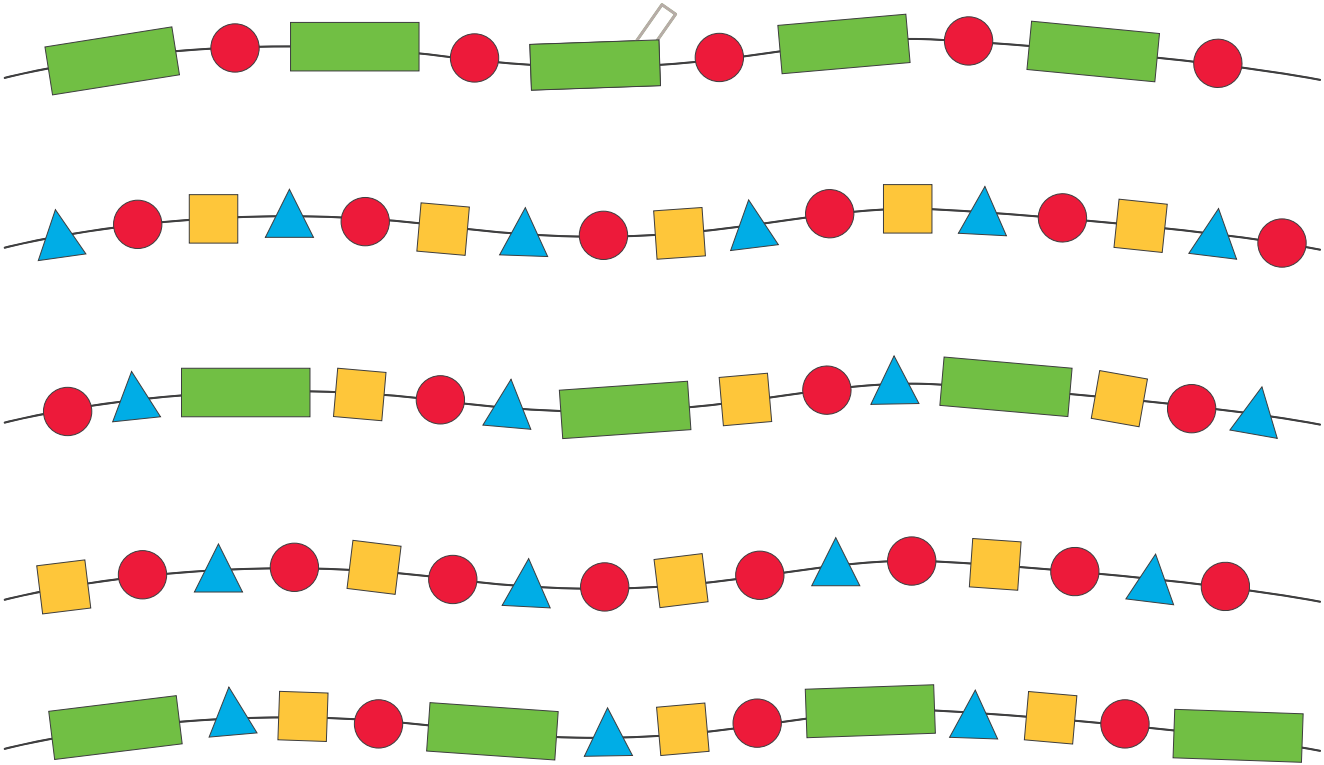

Test 1, S. 61

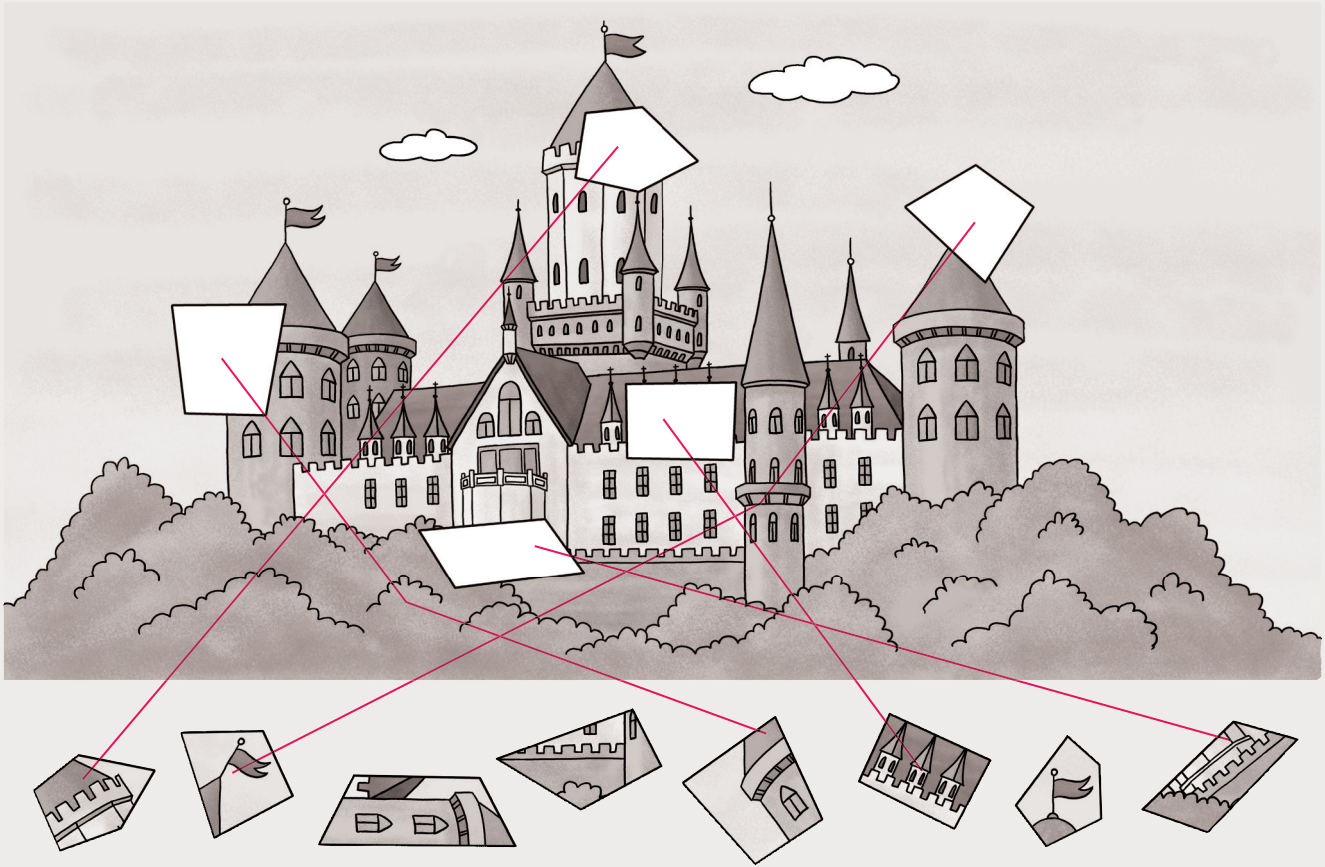

1 Zeichne die Spiegelachse ein.

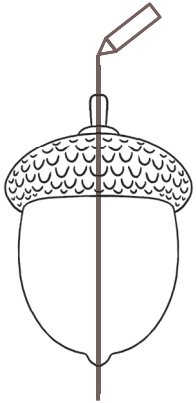

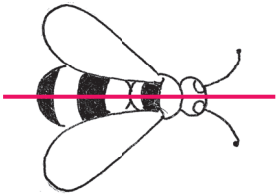

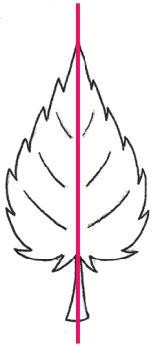

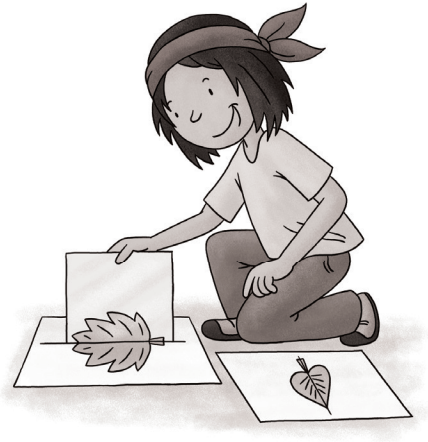

2

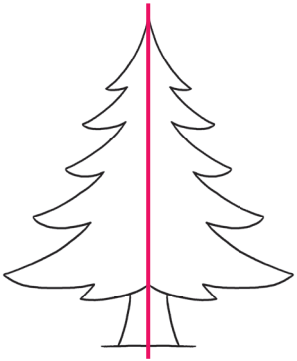

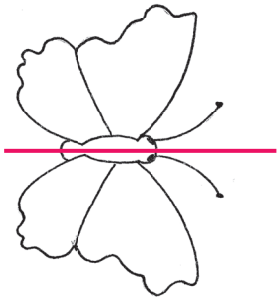

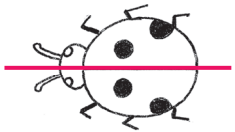

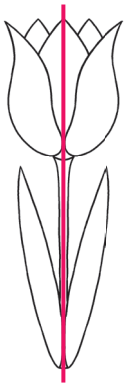

1 Finde die Fehler. Kreise sie ein.

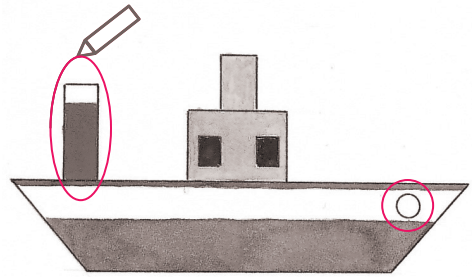

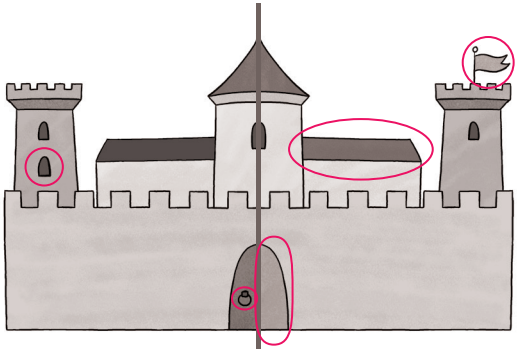

2

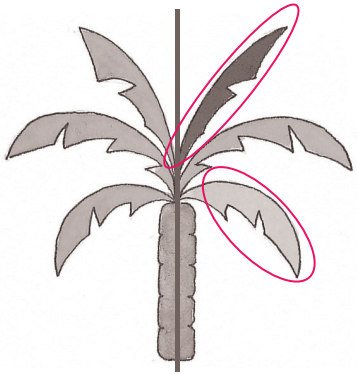

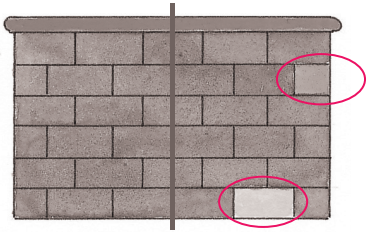

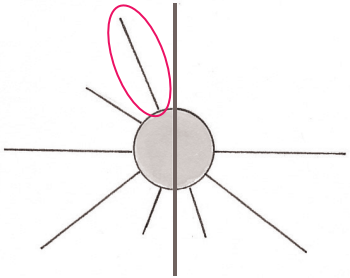

1 Zeichne die Spiegelbilder.

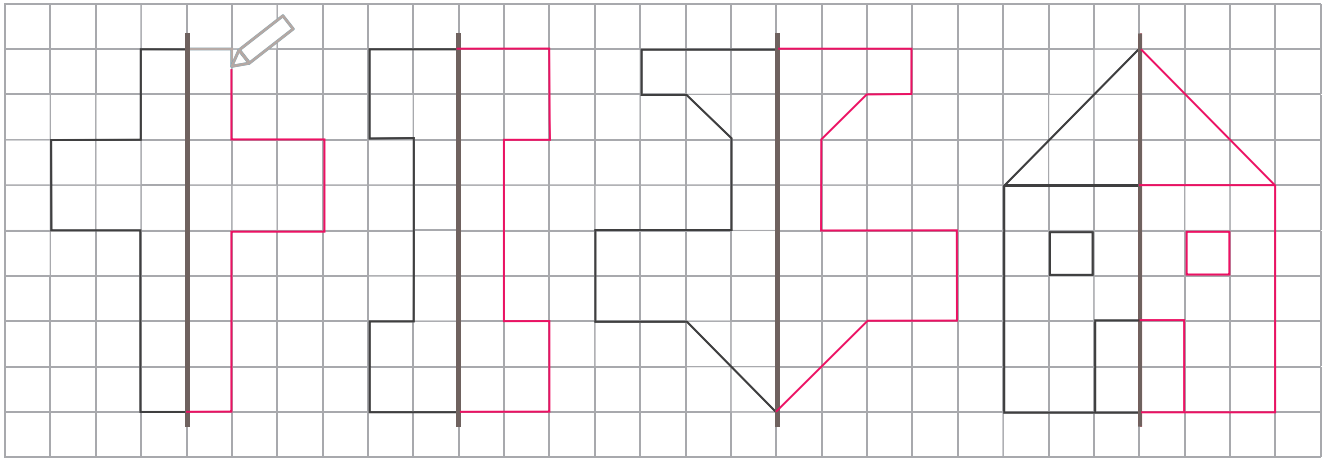

2

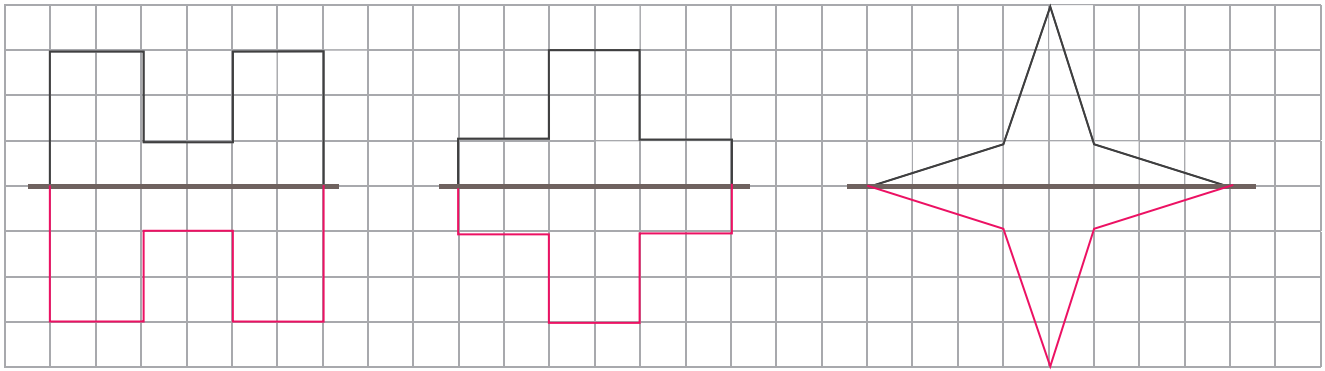

1 Zeichne die Spiegelbilder.

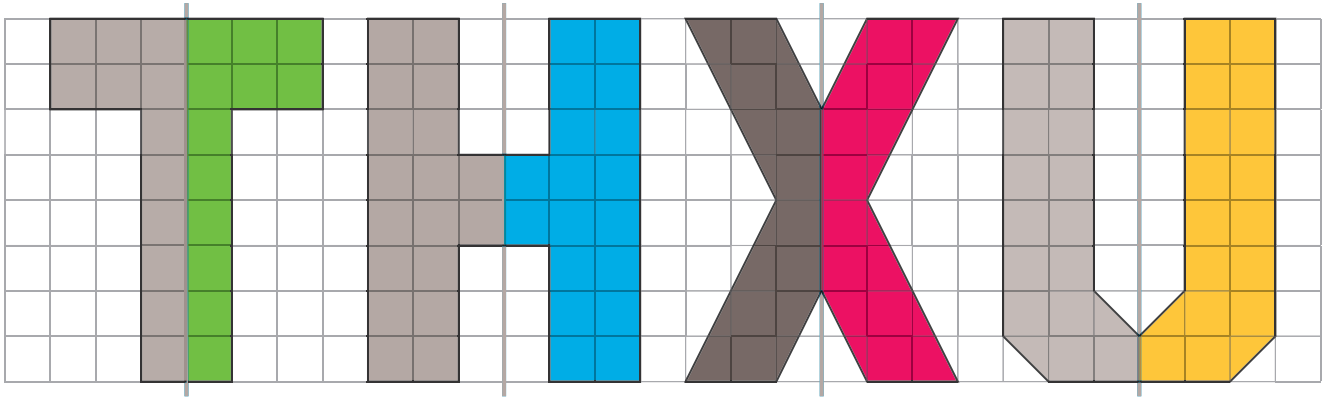

2

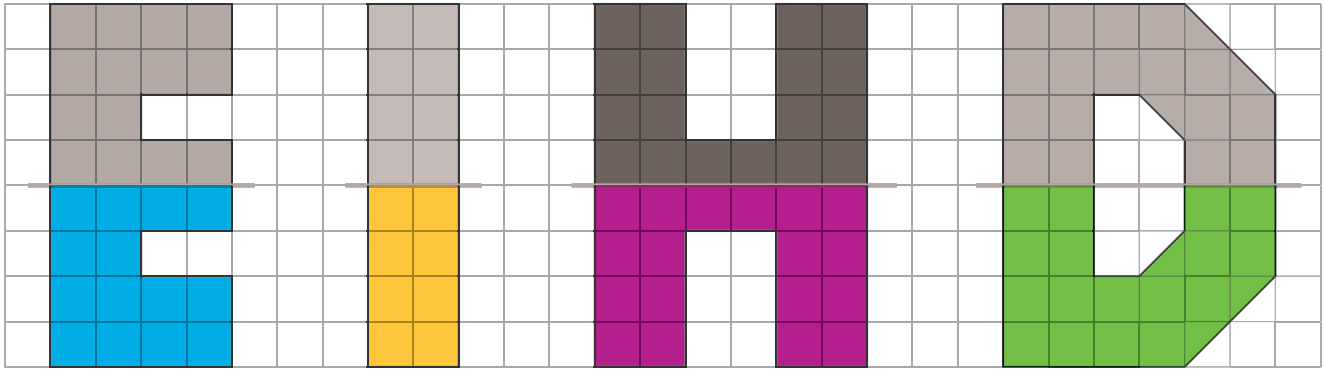

1 Was gehört zusammen? Verbinde.

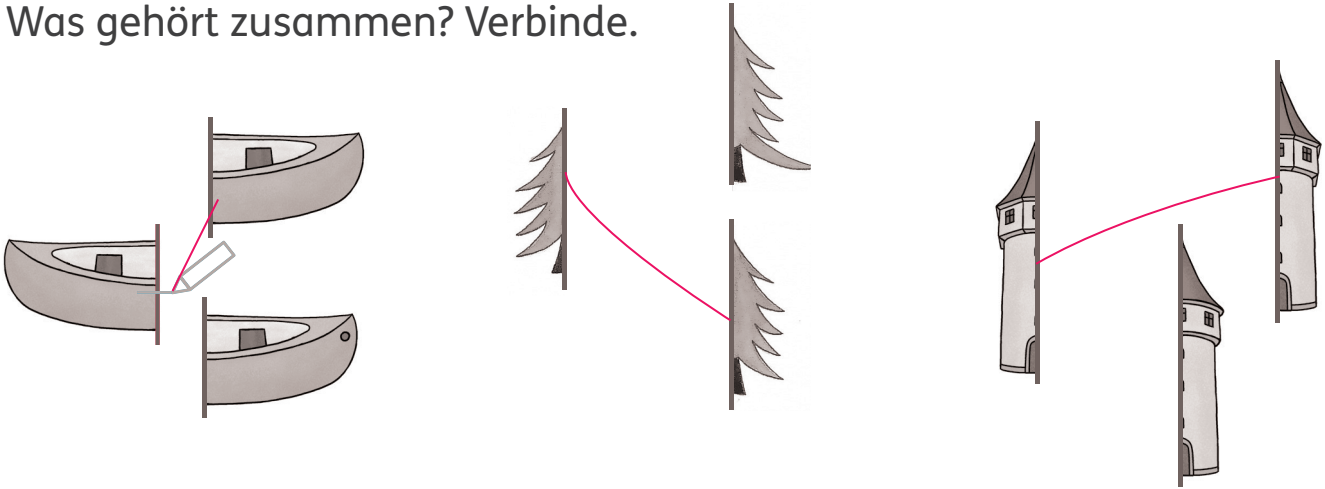

2

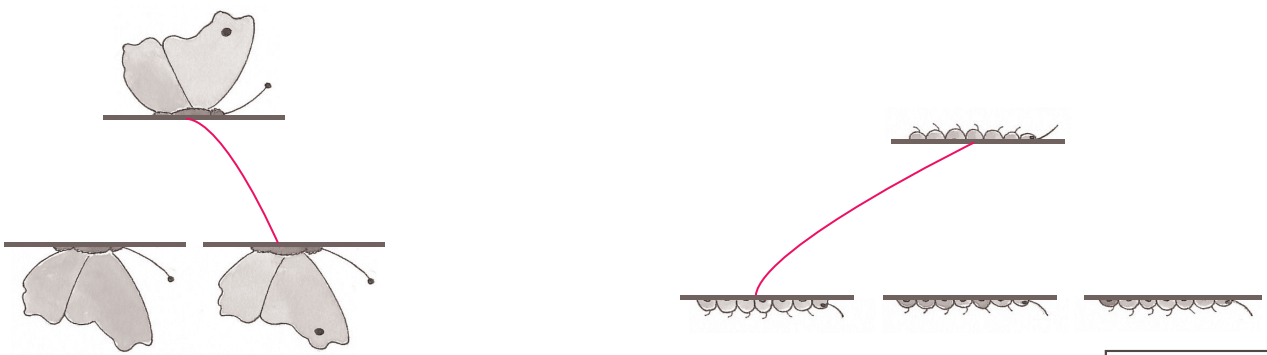

Test 2, S. 62

Gestalte ein Bild. Hast Du noch weitere Ideen?

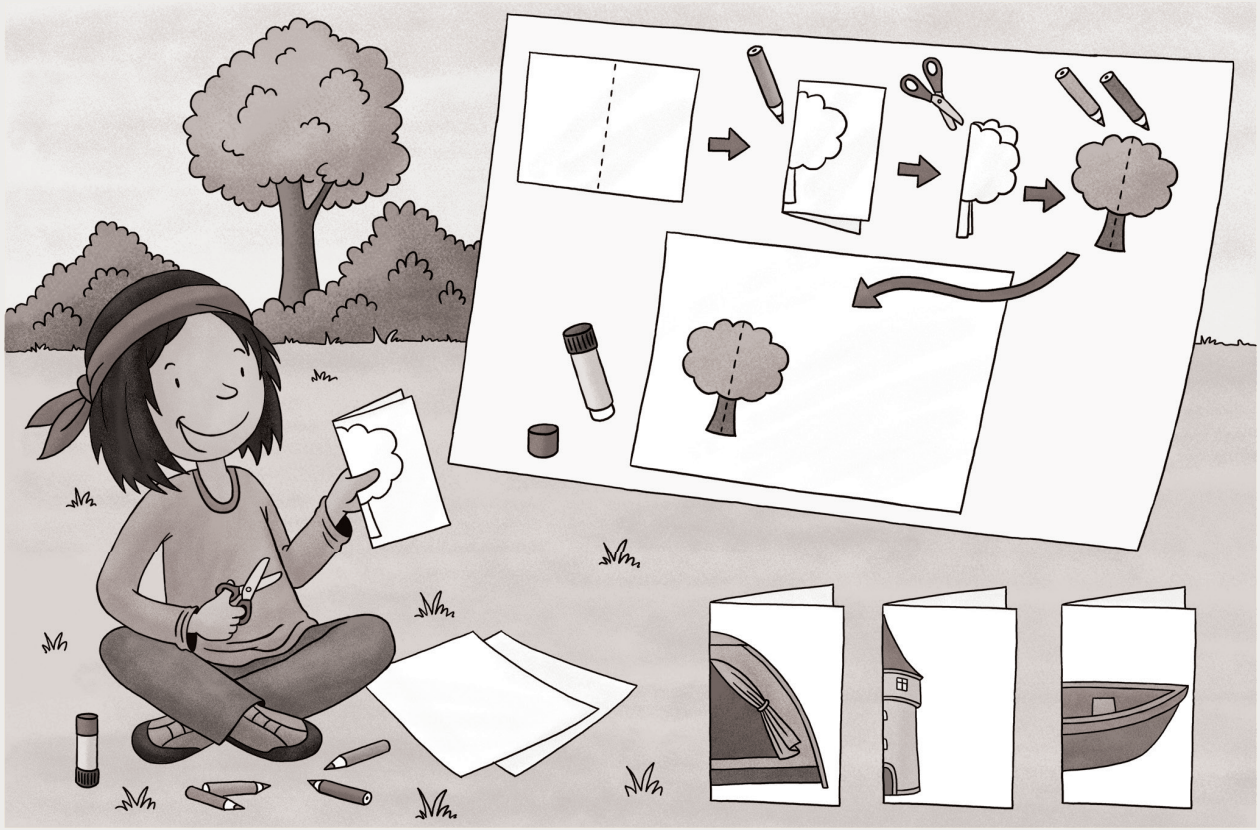

1 Übertrage.

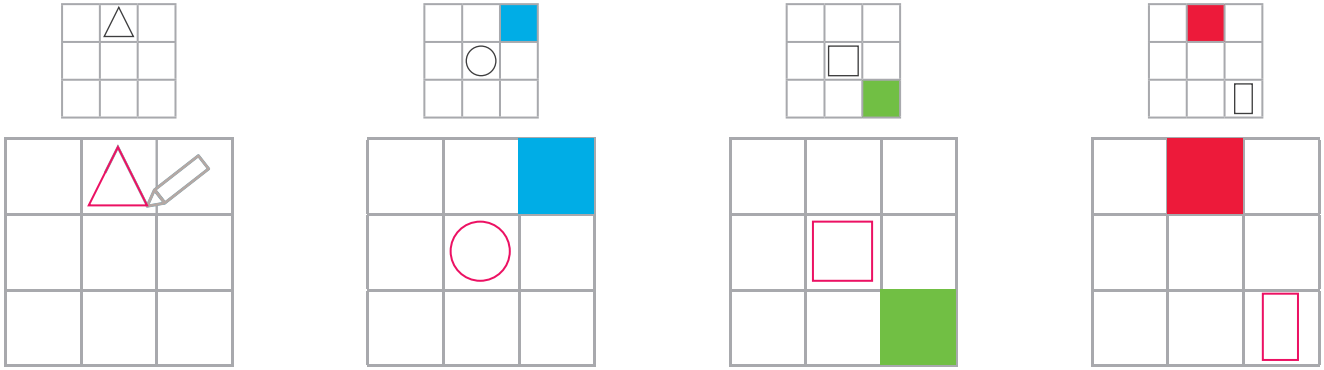

2

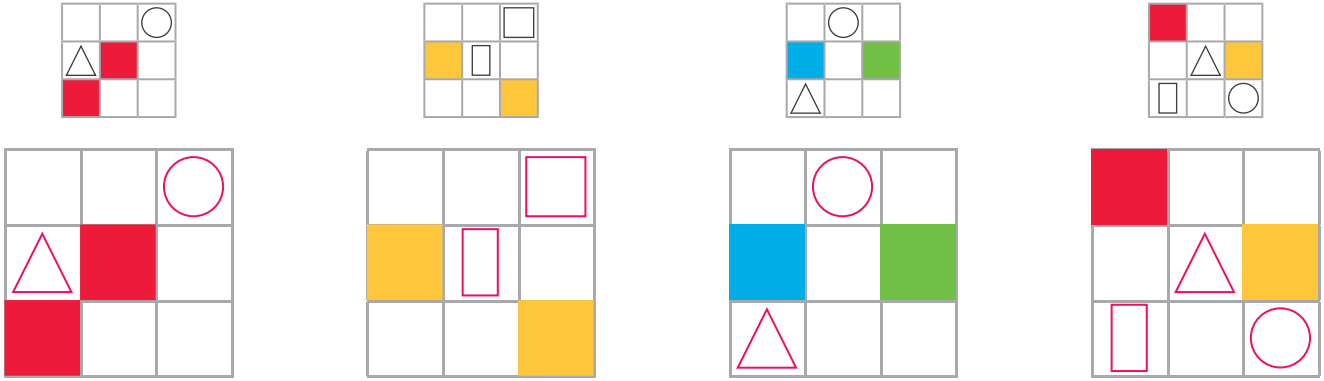

1

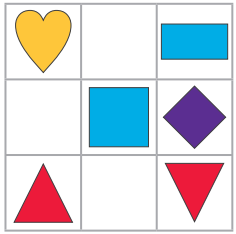

Was liegt an welcher Stelle? Zeichne ein.

links oben

in der Mitte

rechts unten

rechts oben

links unten

in der Mitte rechts

2

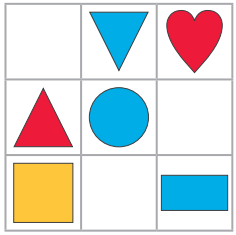

rechts unten

in der Mitte

rechts oben

in der Mitte links

links unten

in der Mitte oben

3

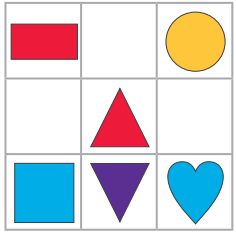

in der Mitte

rechts oben

links unten

rechts unten

links oben

in der Mitte unten

1 Wo findest du die Tiere?

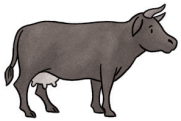

A 3

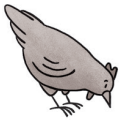

D 1

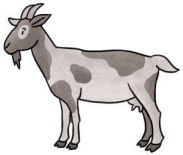

A 5

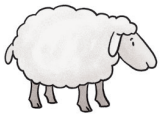

C 2

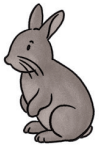

C 4

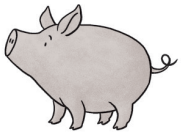

E 5

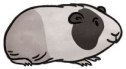

E 2

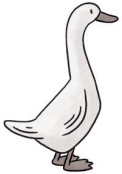

B 1

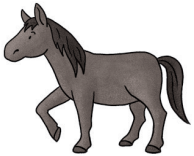

D 3

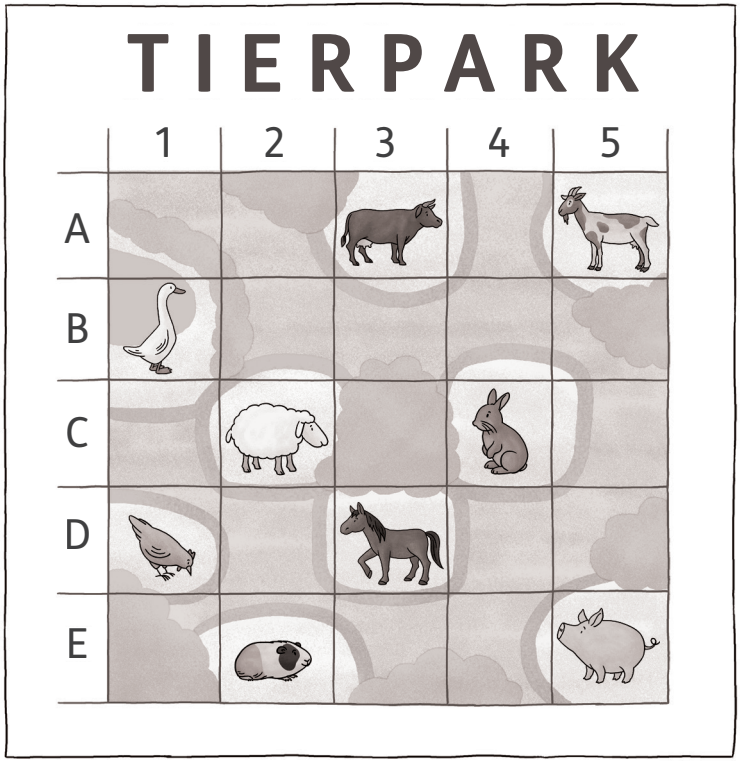

1 Trage die Formen in den Plan ein.

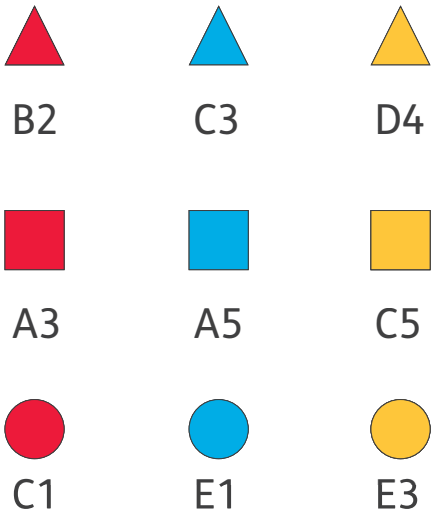

	1	2	3	4	5
A					
B					
C					
D					
E					

1 Wer sieht welches Bild? Verbinde.

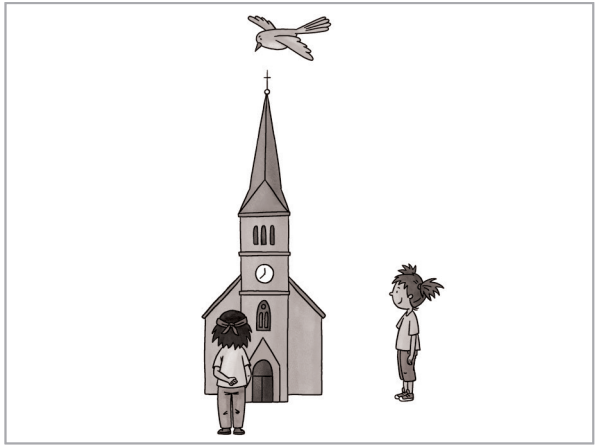

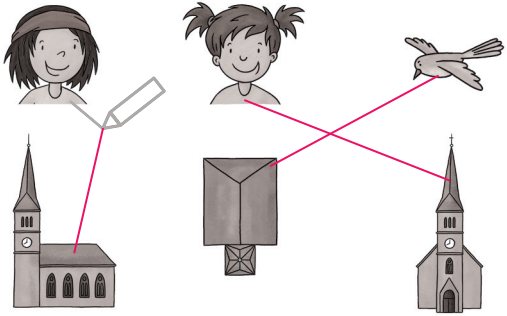

2

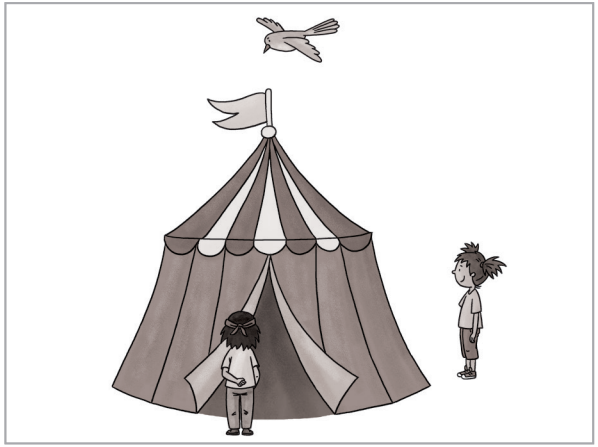

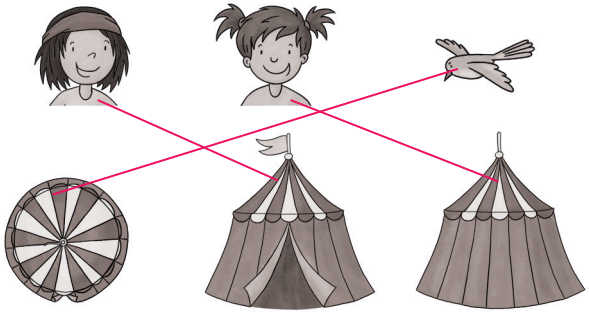

1

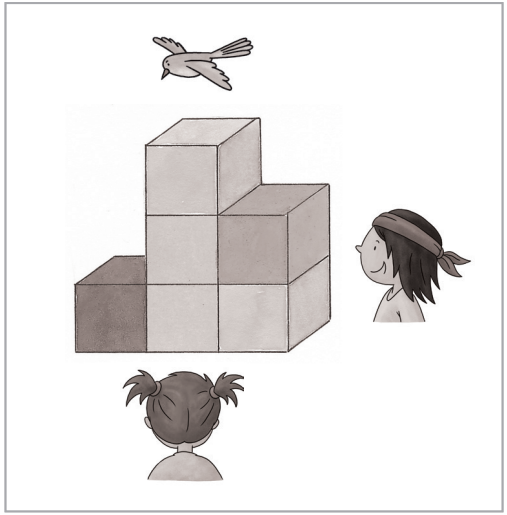

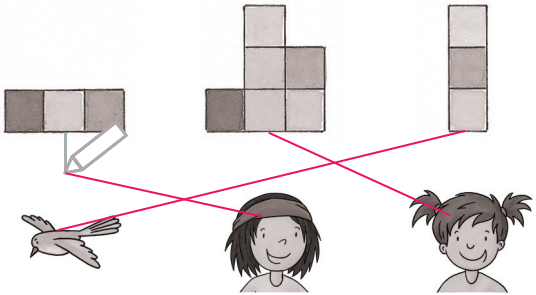

2

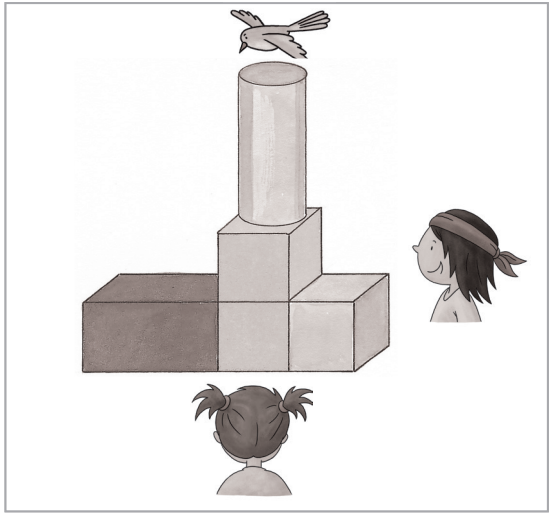

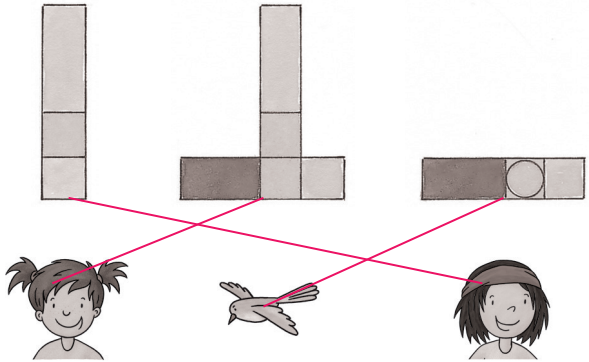

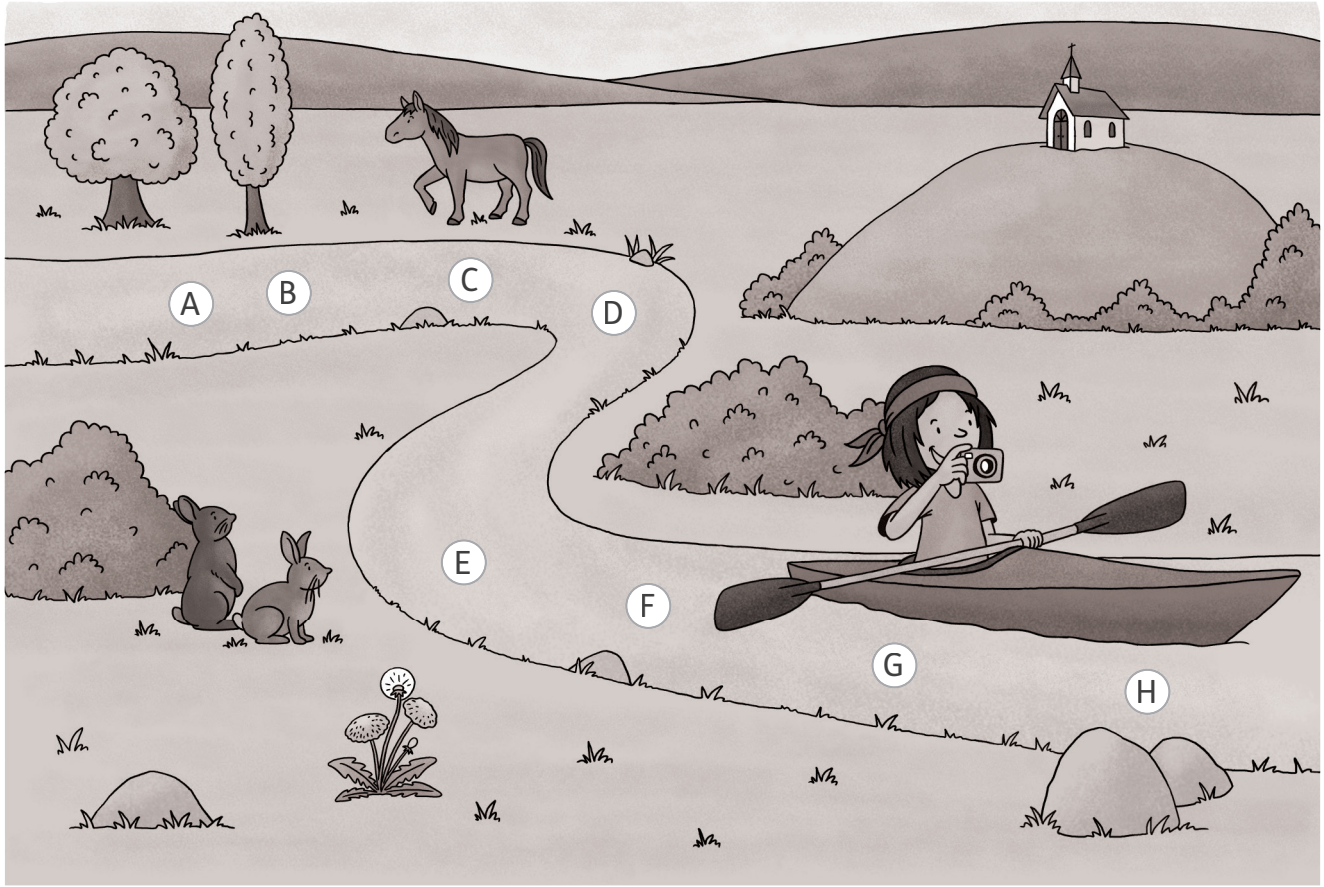
A
B
C
D
E
F
G
H

1 Was sieht Anoki wo? Trage die richtigen Buchstaben ein.

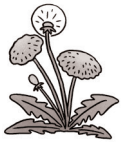

G

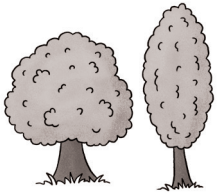

A

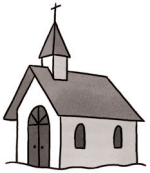

H

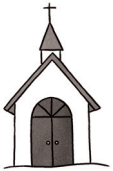

D

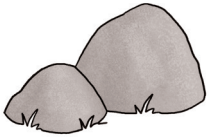

F

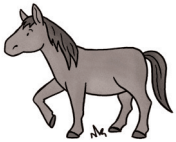

C

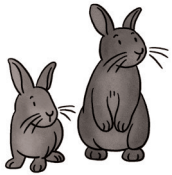

E

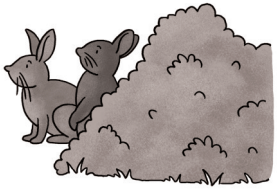

B

1 Verbinde.

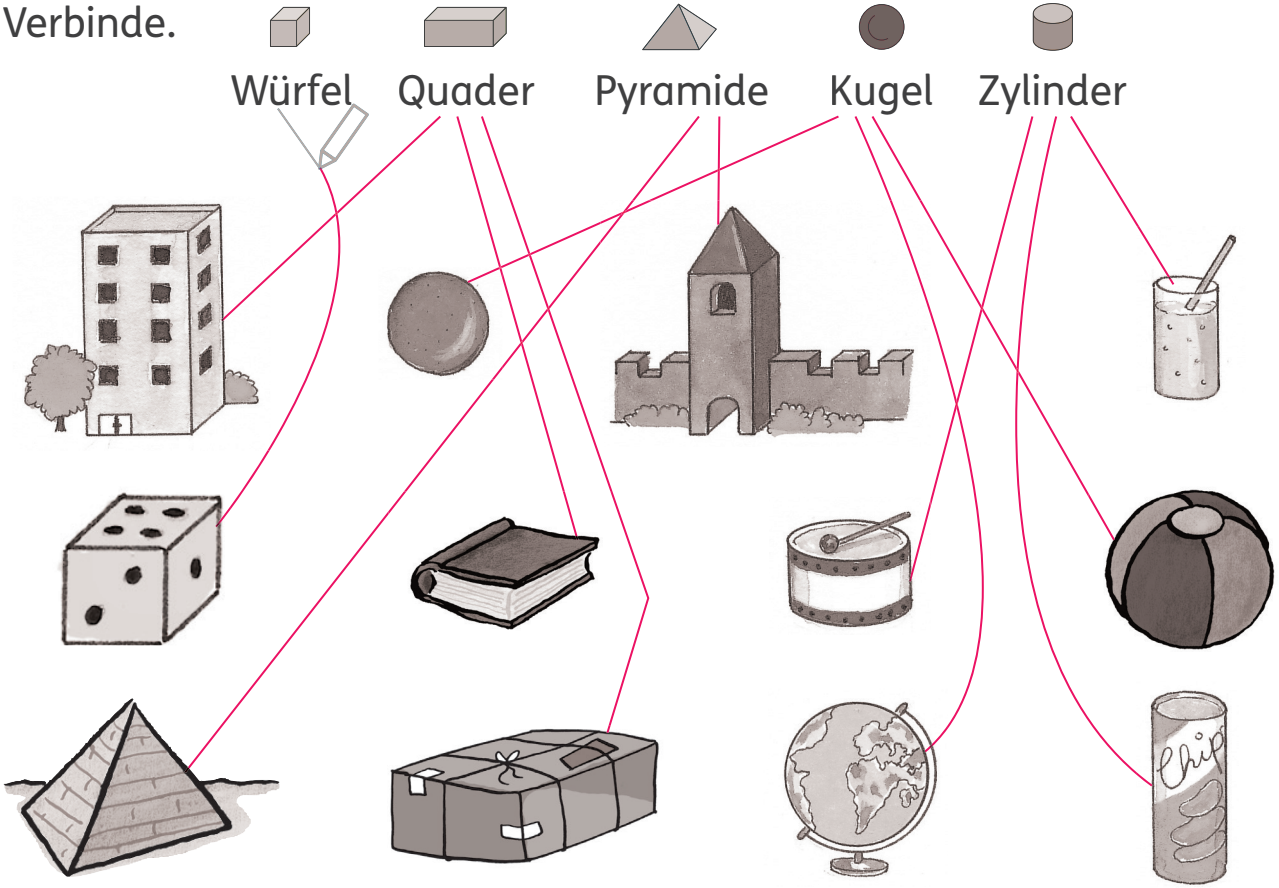

1 Male aus und zähle.

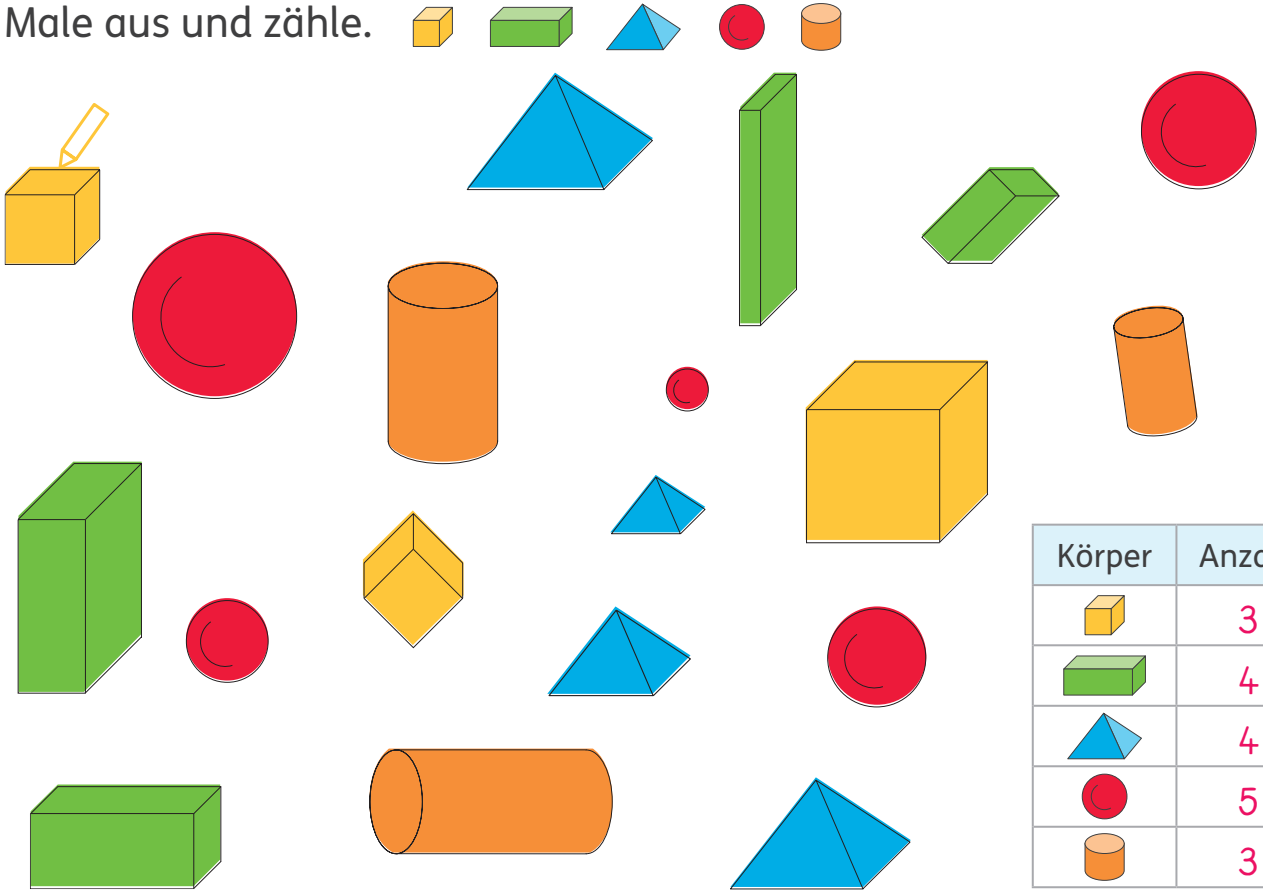

Körper	Anzahl
	3
	4
	4
	5
	3

1 Zeichne die Körper.

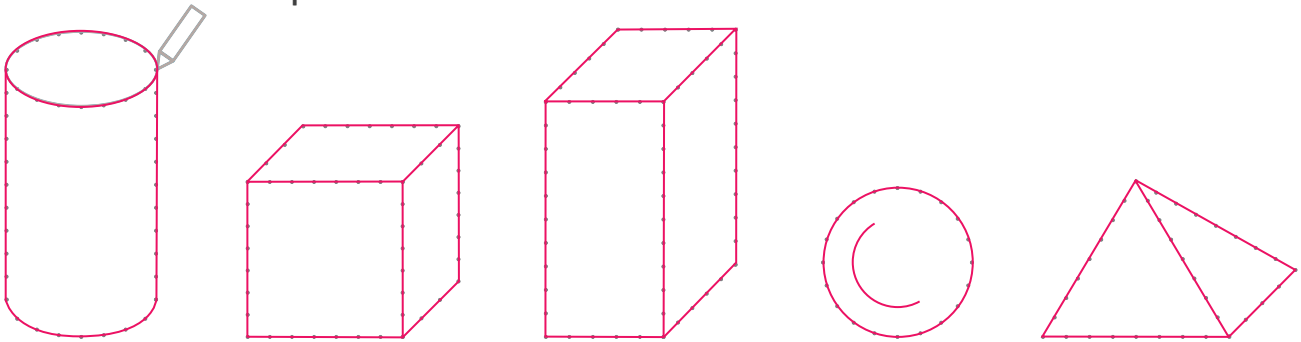

Zylinder Würfel Quader Kugel Pyramide

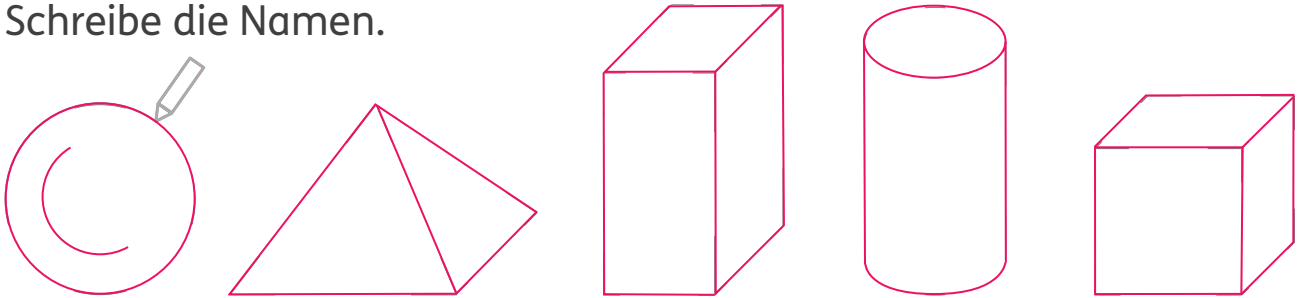

2 Schreibe die Namen.

Kugel Pyramide Quader Zylinder Würfel

1

Ergänze die Steckbriefe.

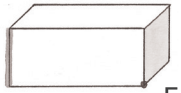

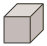

Name: Würfel
Anzahl der Ecken: 8
Anzahl der Kanten: 12
Anzahl der Flächen: 6
Kann rollen: nein
Kann kippen: ja

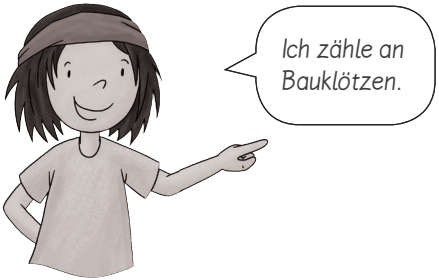

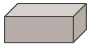

Name: Quader
Anzahl der Ecken: 8
Anzahl der Kanten: 12
Anzahl der Flächen: 6
Kann rollen: nein
Kann kippen: ja

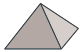

Name: Pyramide
Anzahl der Ecken: 5
Anzahl der Kanten: 8
Anzahl der Flächen: 5
Kann rollen: nein
Kann kippen: ja

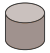

Name: Zylinder
Anzahl der Ecken: 0
Anzahl der Kanten: 2
Anzahl der Flächen: 3
Kann rollen: ja
Kann kippen: ja

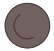

Name: Kugel
Anzahl der Ecken: 0
Anzahl der Kanten: 0
Anzahl der Flächen: 1
Kann rollen: ja
Kann kippen: nein

1 Zeichne den Bauplan der Würfelgebäude.

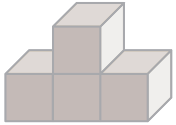

1	2	1

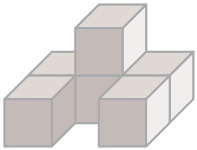

1	2	1
1		1

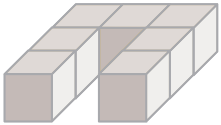

1	1	1
1		1
1		1

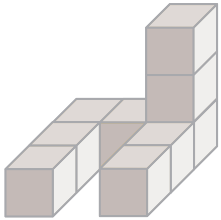

1	1	3
1		1
1		1

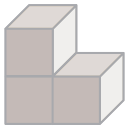

2	1	

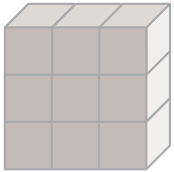

3	3	3

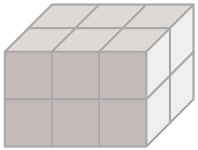

2	2	2
2	2	2

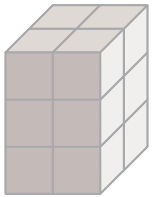

3	3	
3	3	

1 Zeichne den Bauplan der Würfelgebäude.

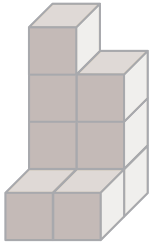

4	3	
1	1	

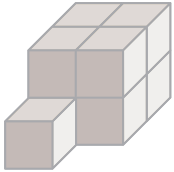

2	2	
2	2	
1		

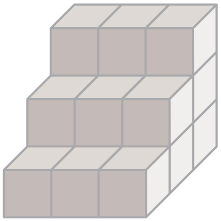

3	3	3
2	2	2
1	1	1

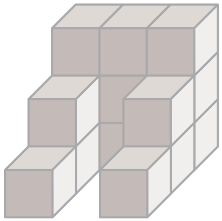

3	3	3
2		2
1		1

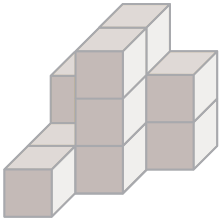

2	3	2	
1	3		
1			

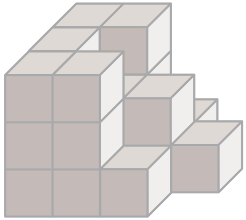

3	3	1	
3	2	2	1
3	3	1	

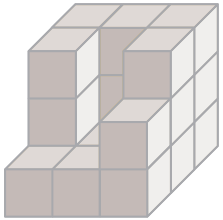

3	3	3
3	1	3
1	1	2

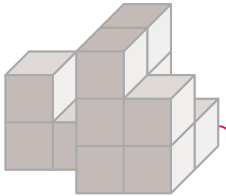

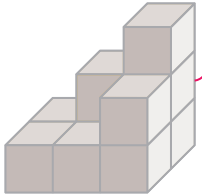

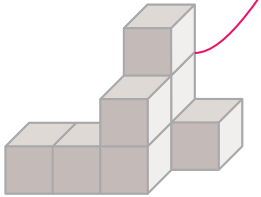

1 Welcher Bauplan passt zu welchem Würfelgebäude? Verbinde.

1	2	3
1	1	2

0	0	3	1
1	1	2	0

2	1	3	1
0	0	3	2

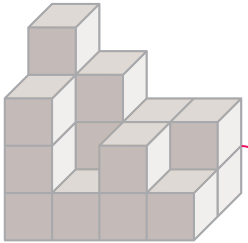

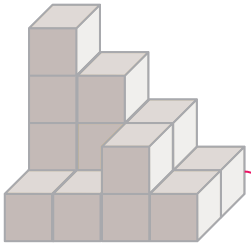

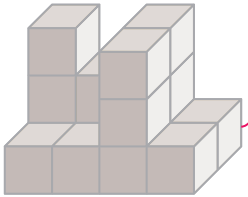

3	2	3	1
1	1	3	1

4	3	2	2
3	1	2	1

4	3	2	1
1	1	2	1

Test 3, S. 63

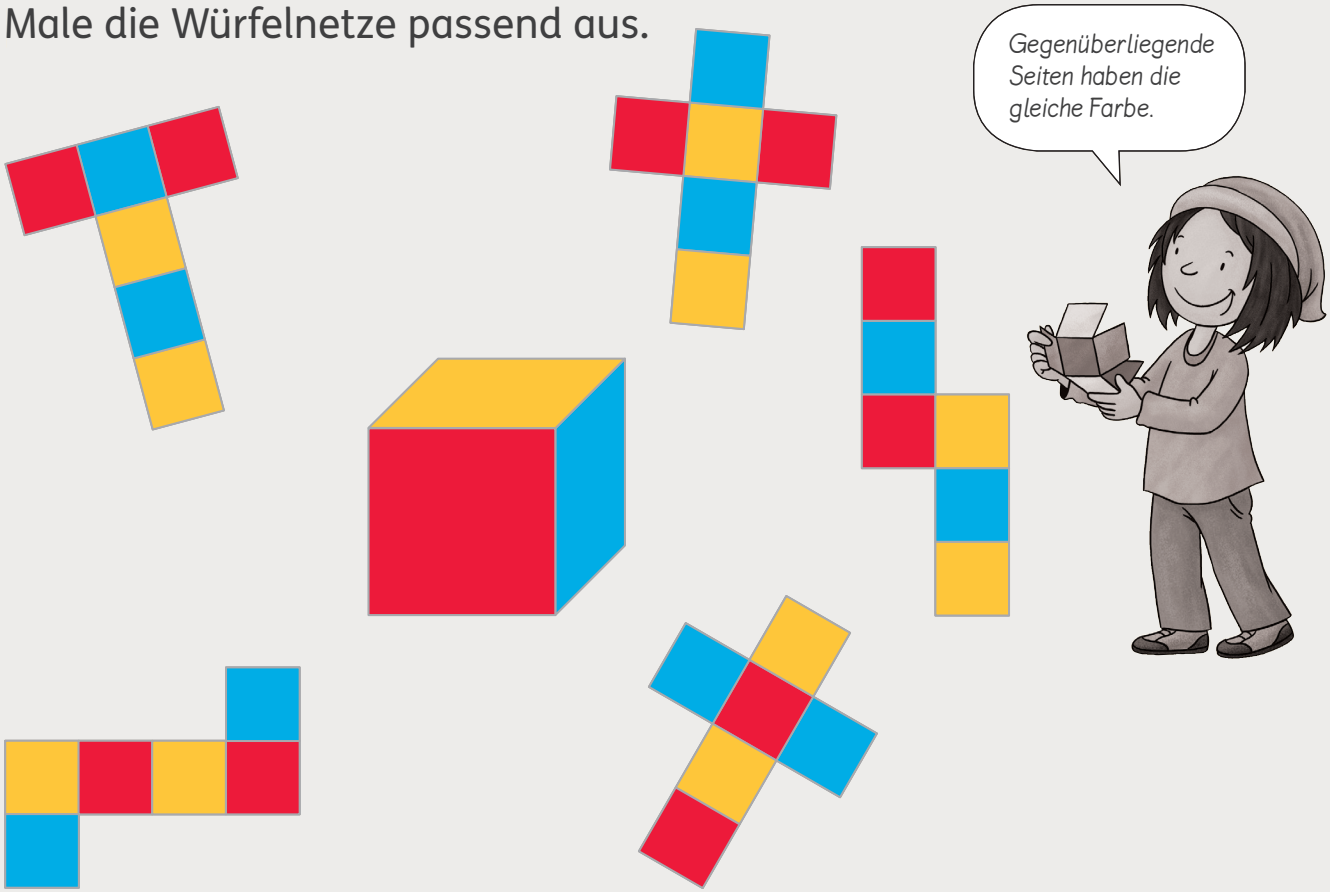

Male die Würfelnetze passend aus.

1 Welche Flächen passen? Male aus.

Würfel

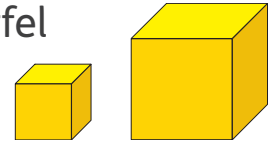

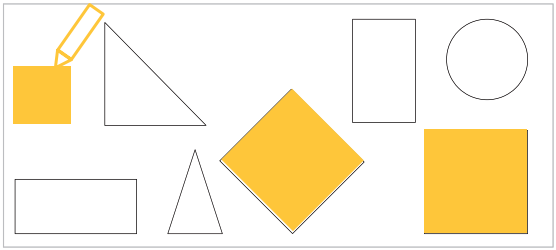

2 Quader

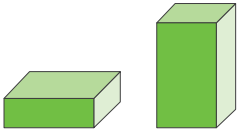

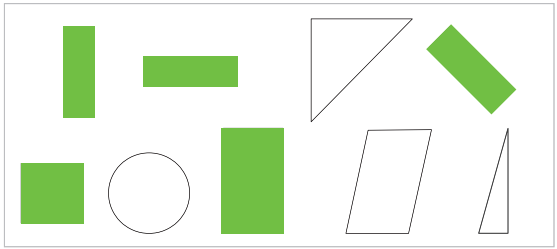

3 Pyramide

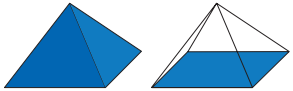

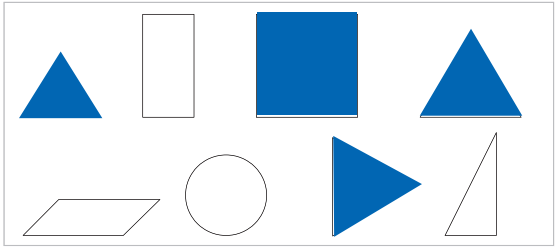

4 Zylinder

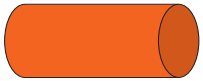

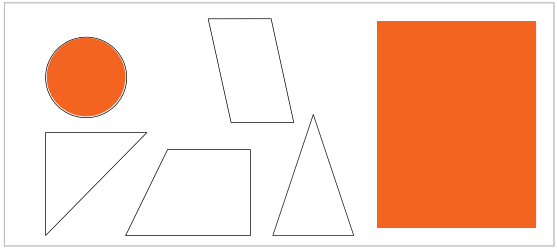

1 Welche Flächen passen? Verbinde.

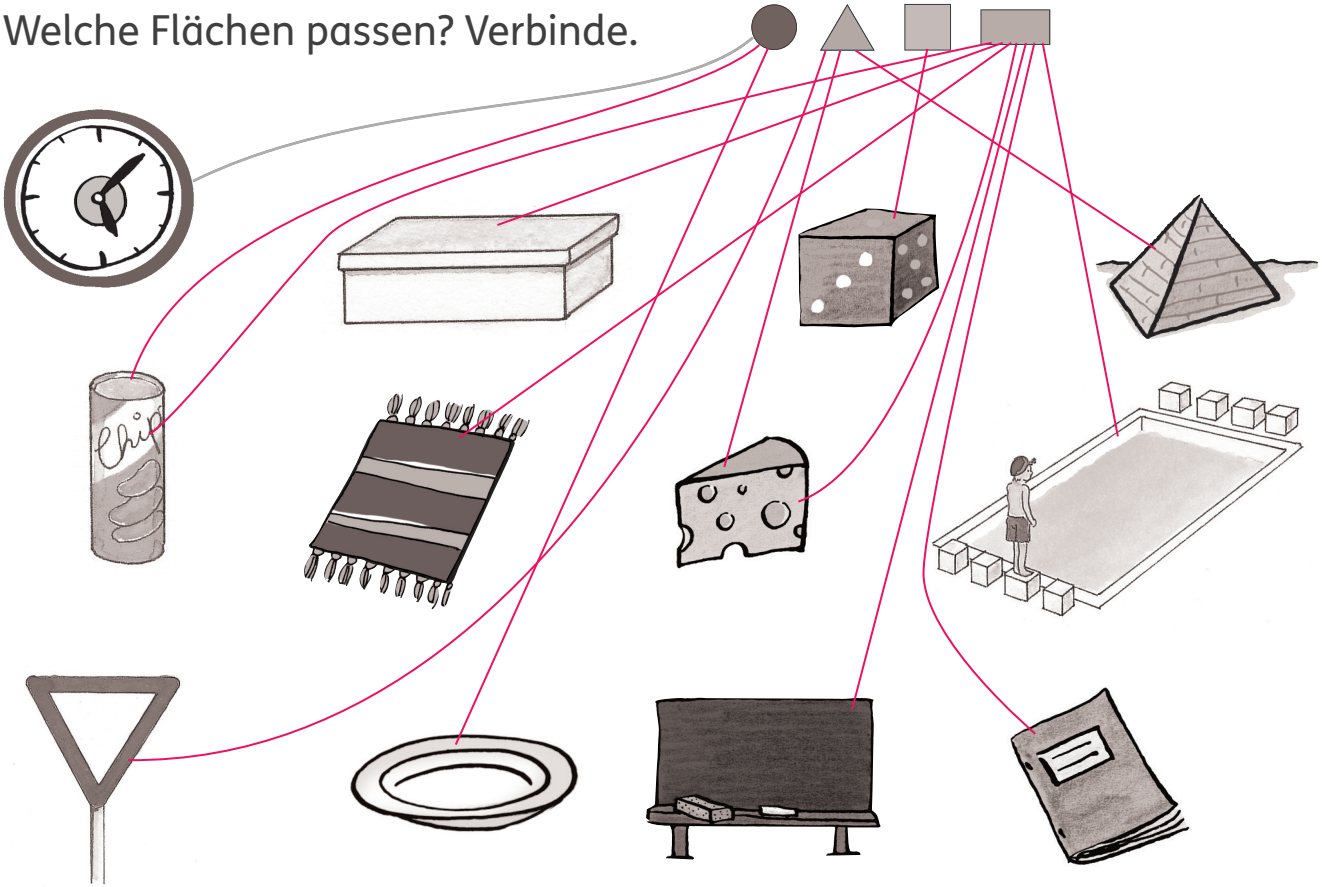

1 Male an. Zähle.

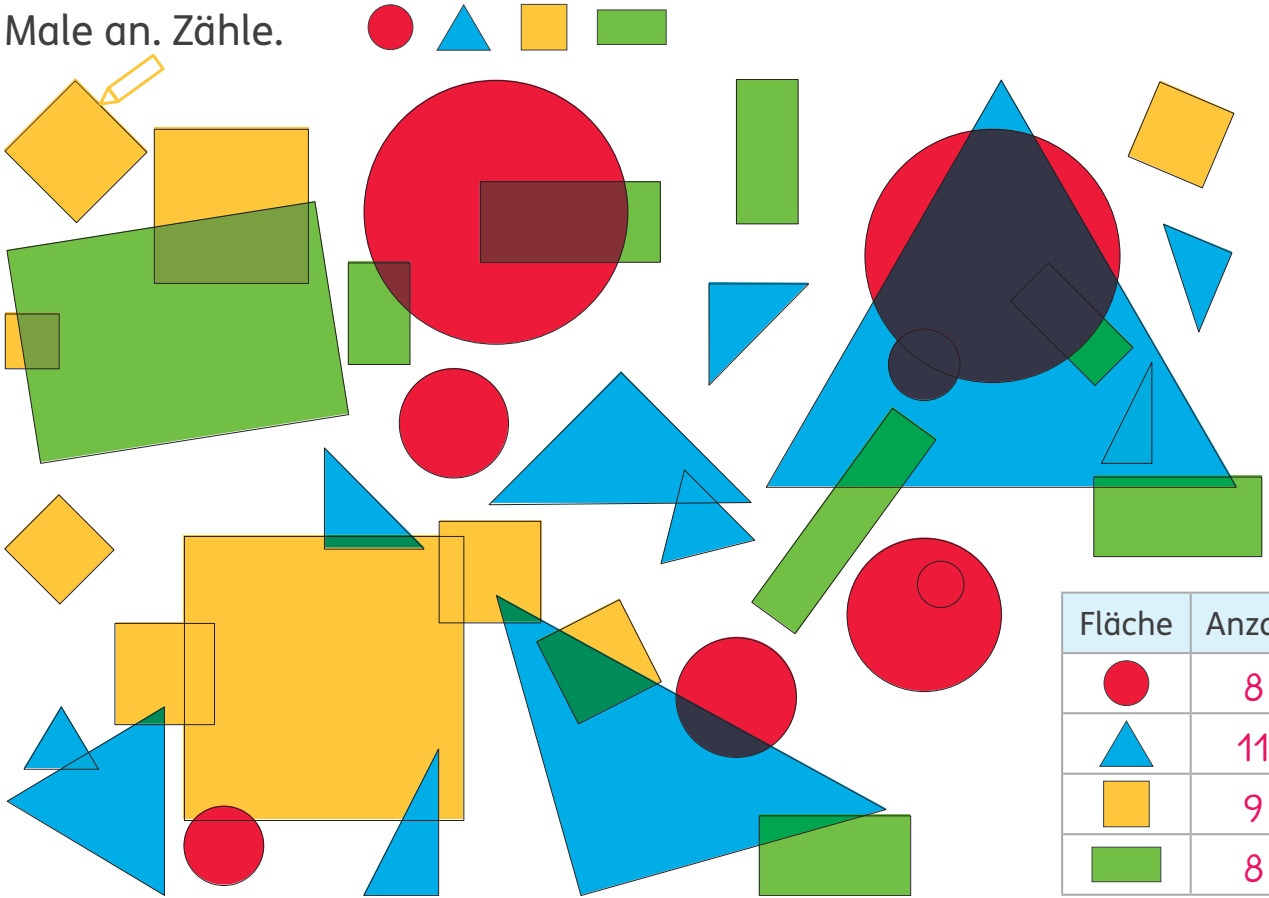

Fläche	Anzahl
●	8
▲	11
■	9
▬	8

1 Zeichne weiter.

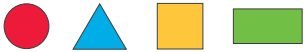

Beispiele

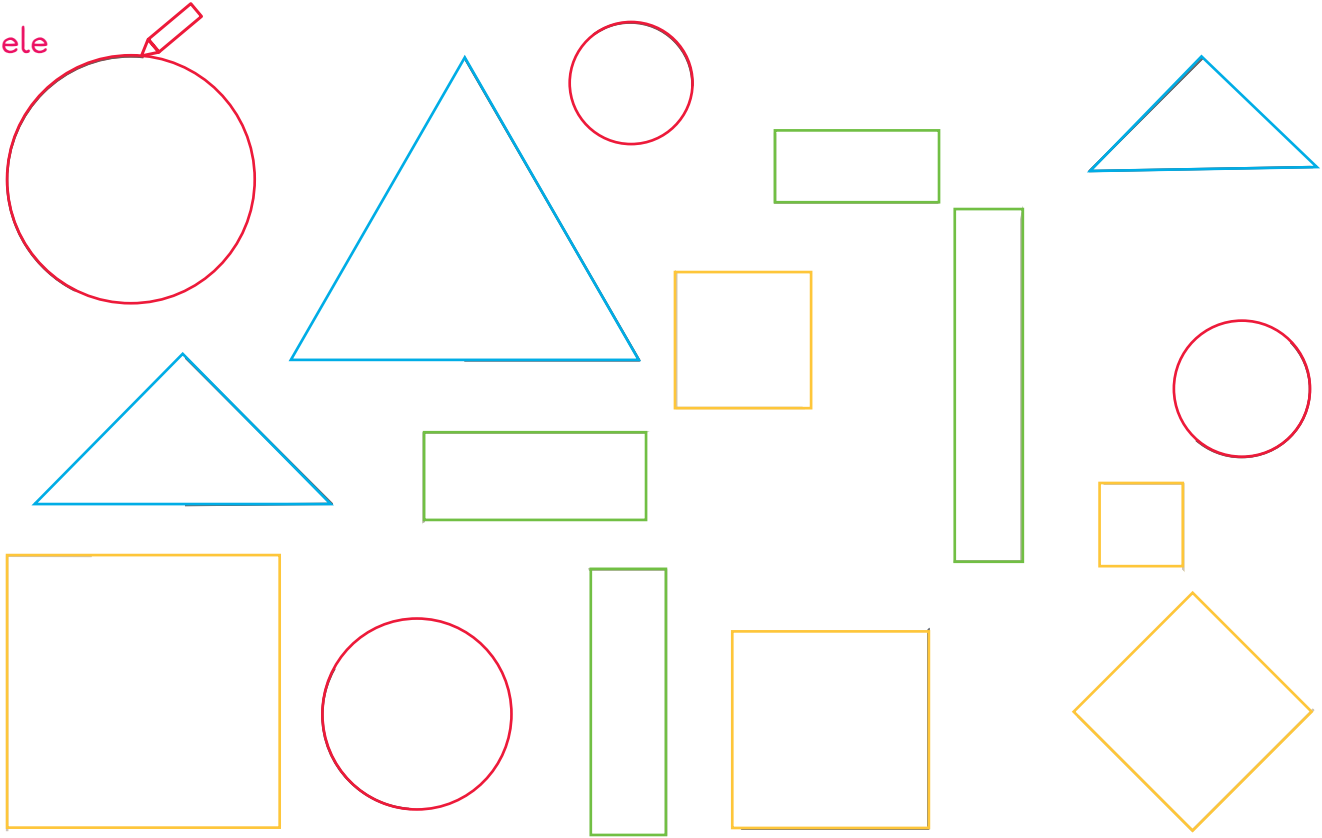

1 Setze die Muster fort.

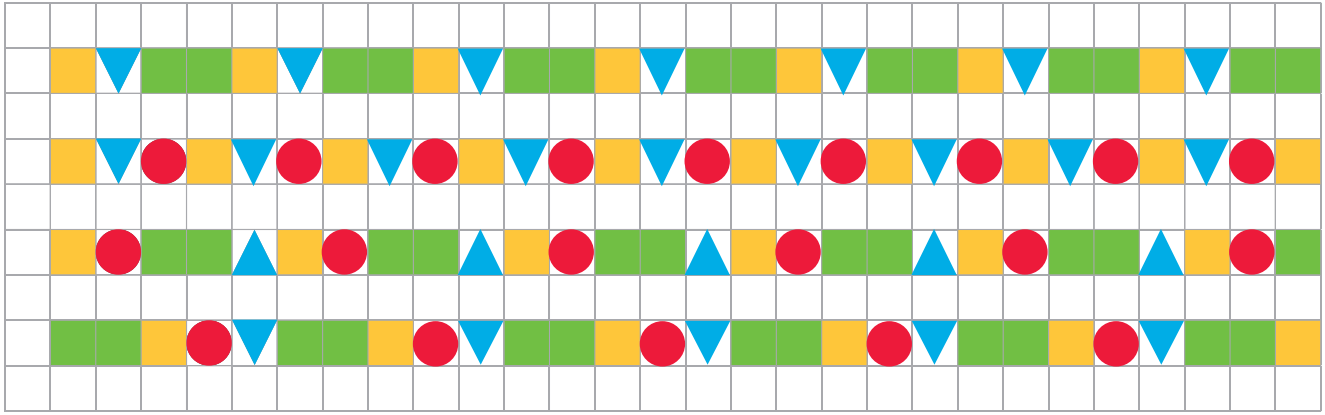

2

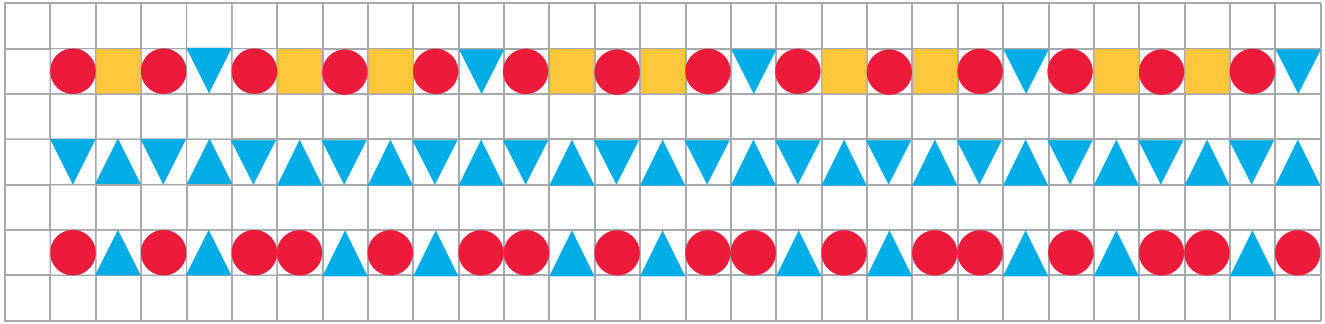

1

Setze die Muster fort.

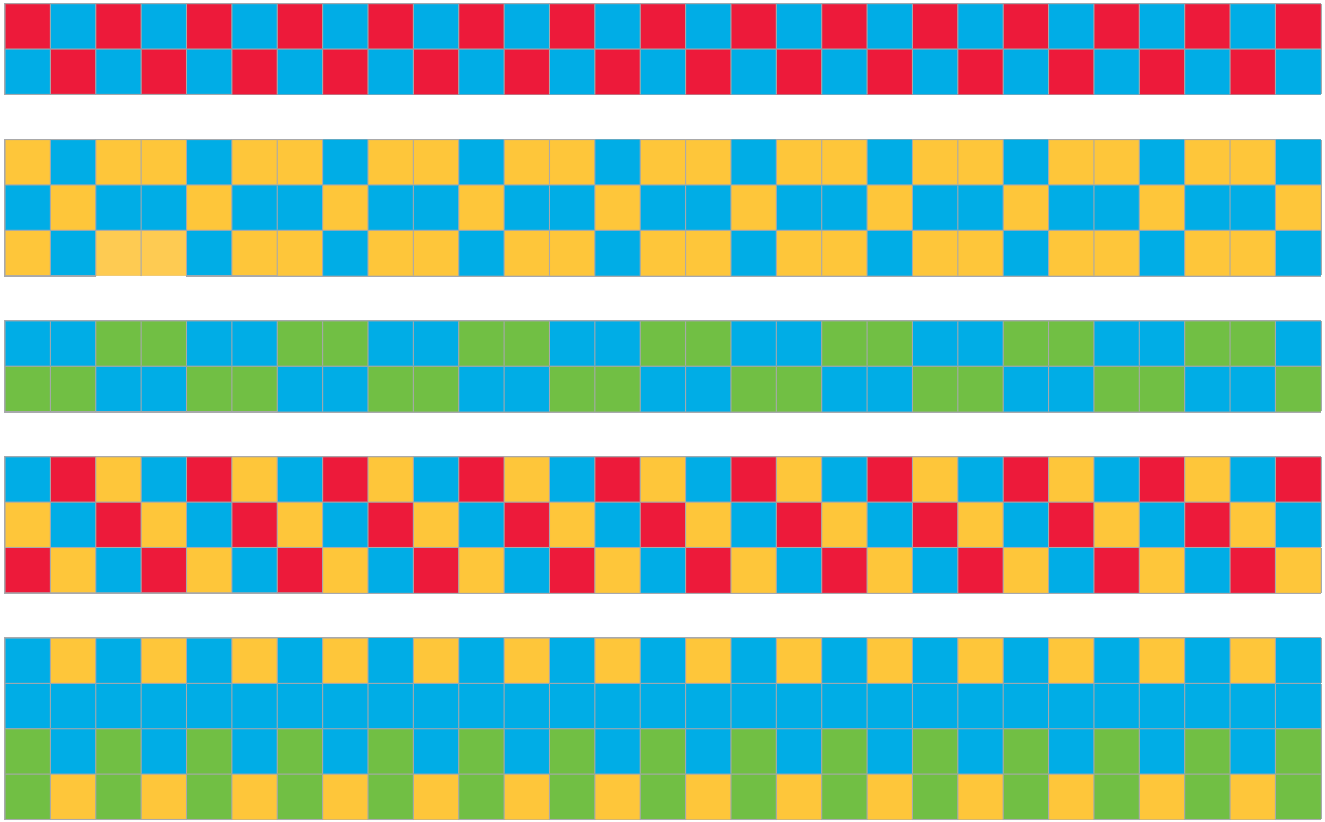

1 Immer zwei Teile gehören zusammen. Verbinde.

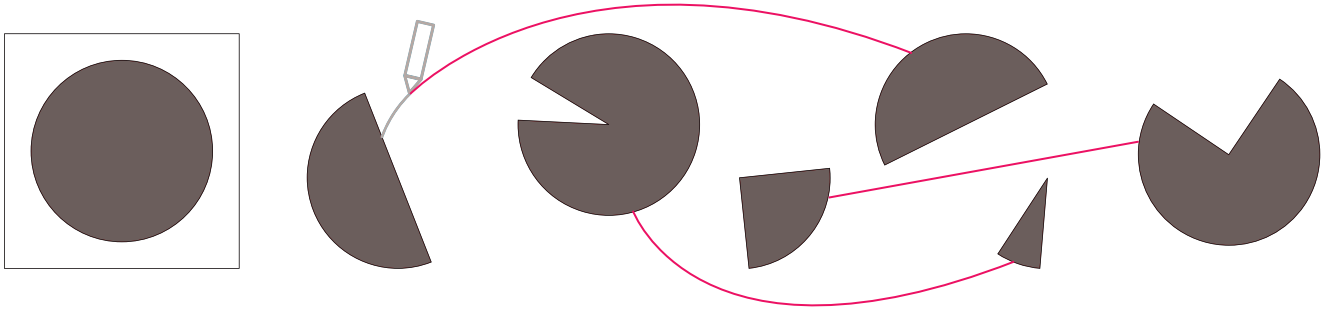

2

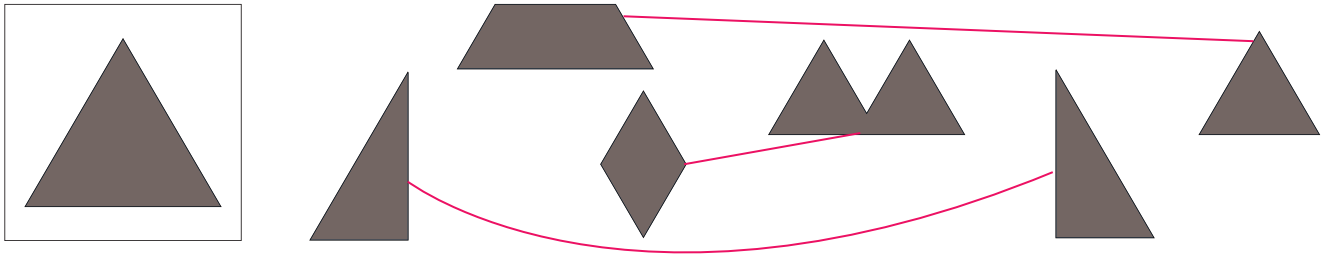

3

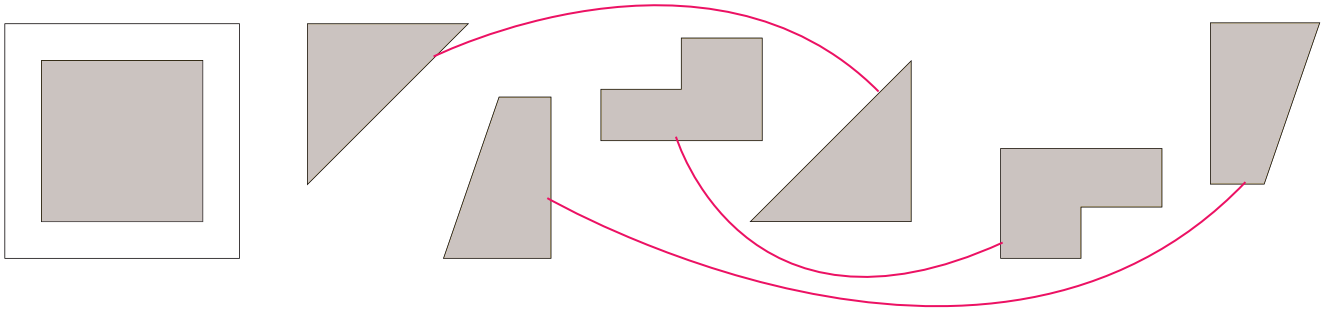

1

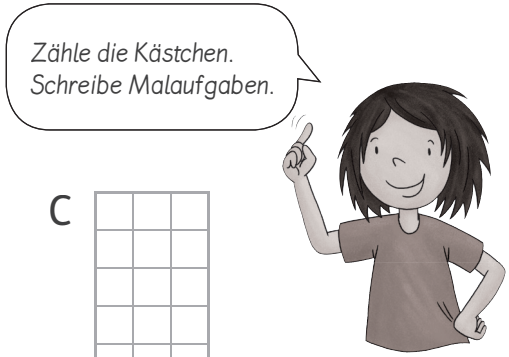

Wie viele Kästchen haben die Rechtecke?
Schätze zuerst.

A 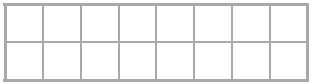

2 · 8 = 16

B 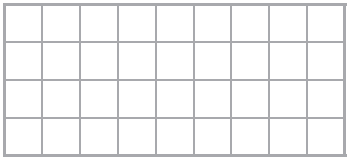

4 · 9 = 36

C 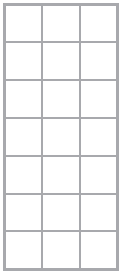

7 · 3 = 21

D 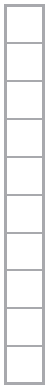

10 · 1 = 10

E 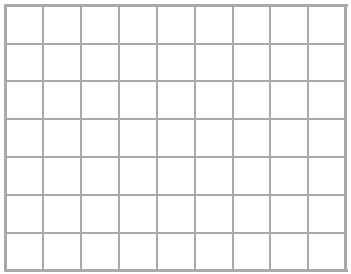

7 · 9 = 63

F 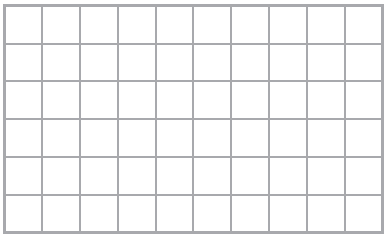

6 · 10 = 60

Das Rechteck E hat die meisten Kästchen.

1 Miss die Seitenlängen der Quadrate.

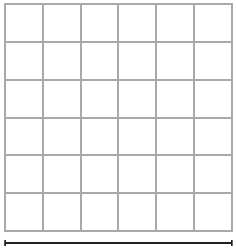

3 cm

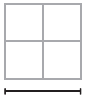

1 cm

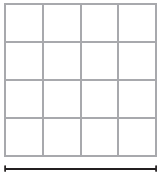

2 cm

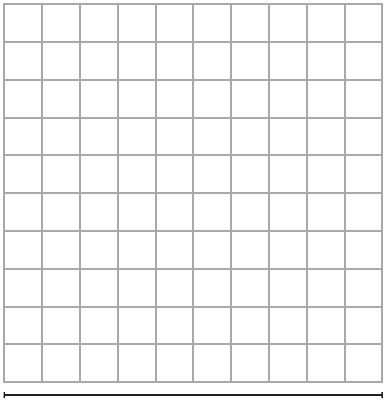

5 cm

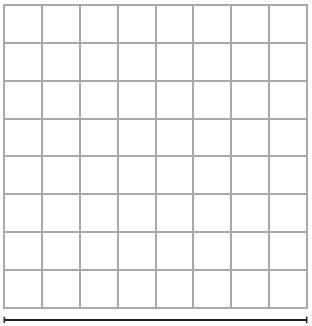

4 cm

2 Zeichne die Quadrate.

Seitenlänge: 3 cm

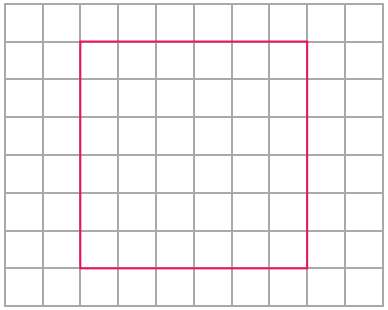

Seitenlänge: 2 cm

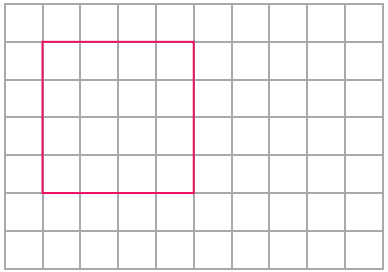

1

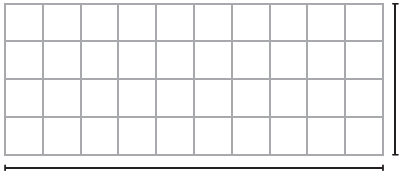

Miss die Seitenlängen der Rechtecke.

2 cm

5 cm

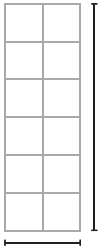

3 cm

1 cm

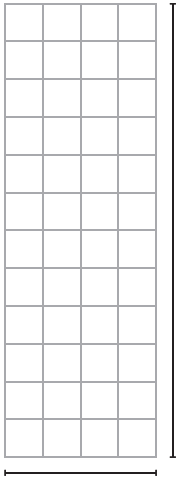

6 cm

2 cm

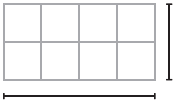

1 cm

2 cm

2 Zeichne die Rechtecke.

Seitenlängen: 3 cm und 2 cm

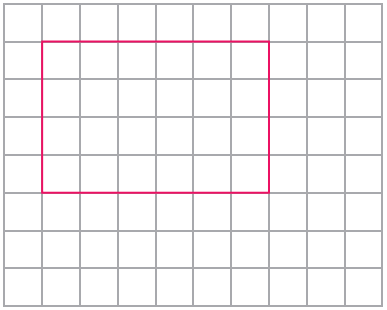

Seitenlängen: 5 cm und 1 cm

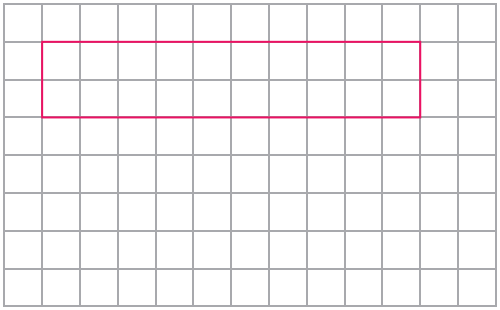

1 Zeichne die Spiegelachsen ein. Wie viele gibt es?

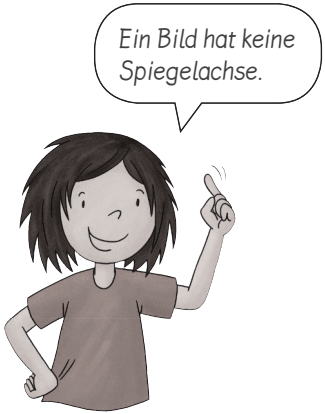

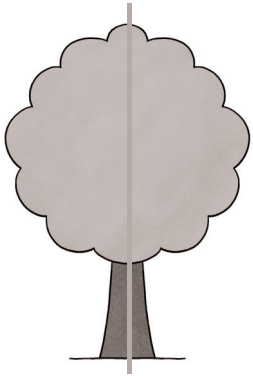

1

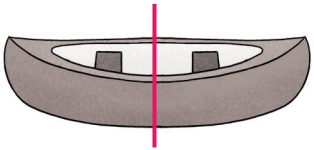

1

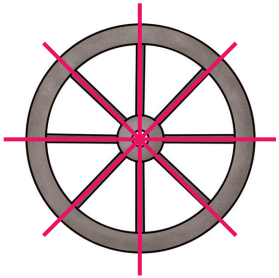

4

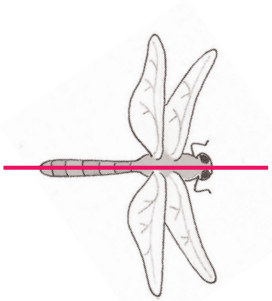

1

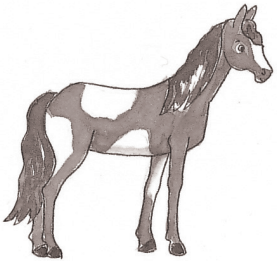

0

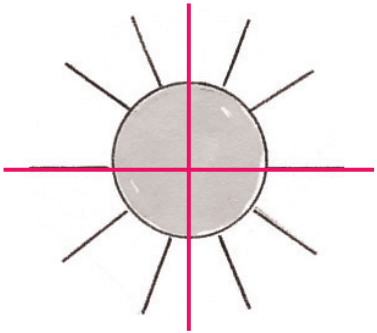

2

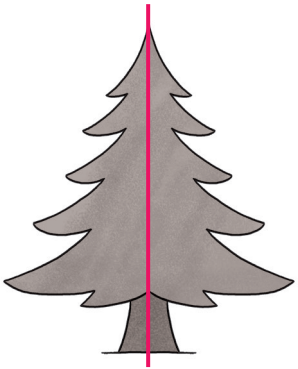

1

1

Finde die Fehler. Kreise sie ein.

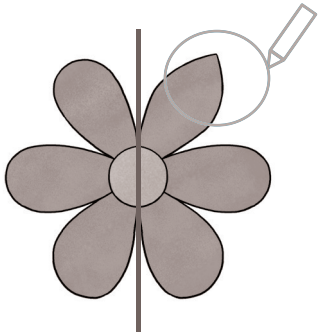

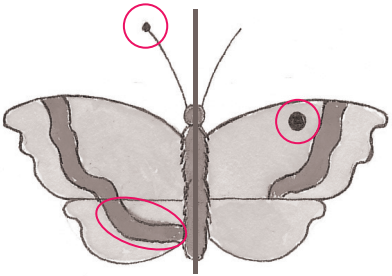

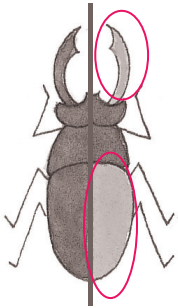

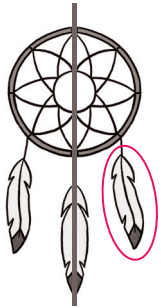

2

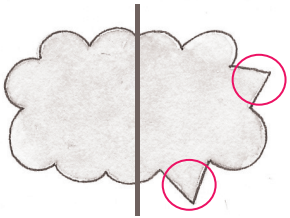

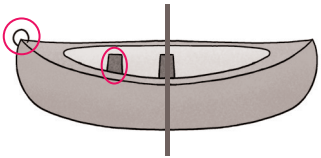

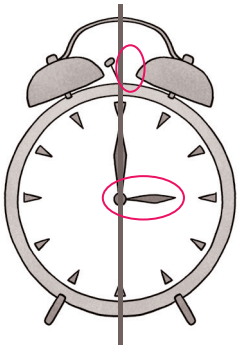

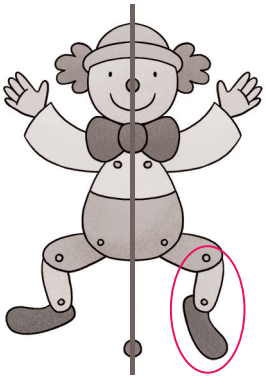

1 Zeichne alle Spiegelachsen ein. Wie viele gibt es?

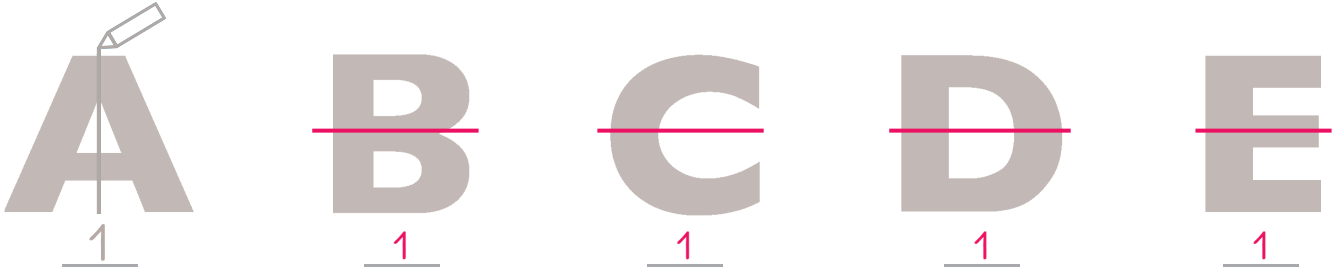

1 1 1 1 1

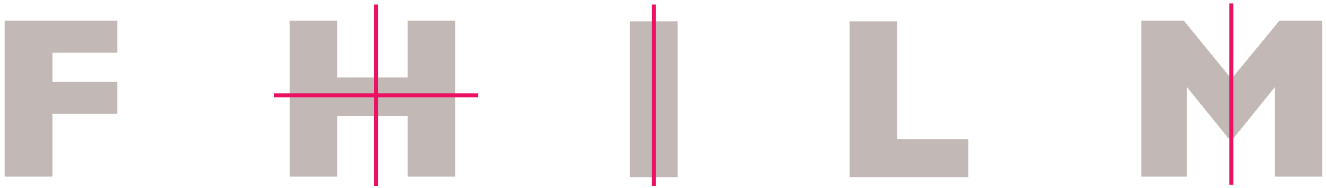

0 2 1 0 1

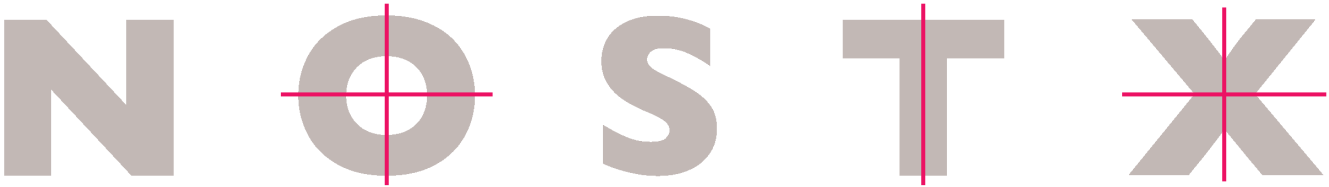

0 2 0 1 2

1 Zeichne alle Spiegelachsen ein. Wie viele gibt es?

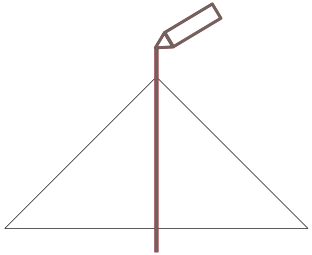

1

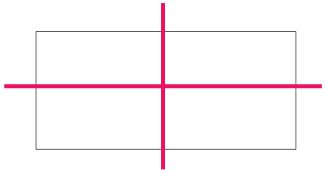

2

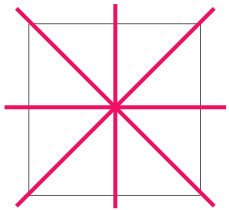

4

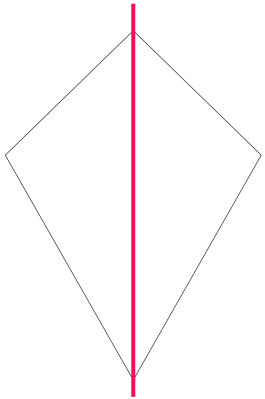

1

2

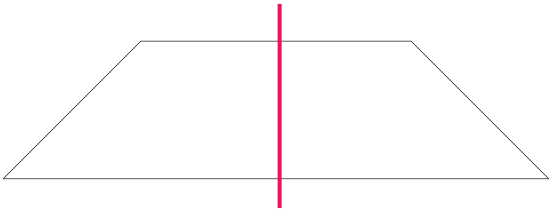

1

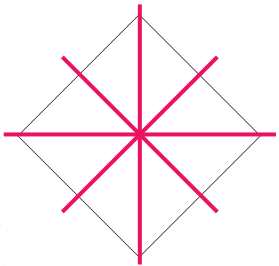

4

3

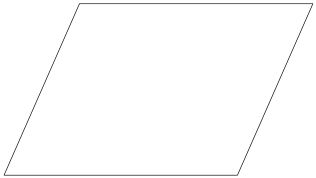

0

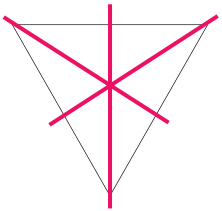

3

Beispiele

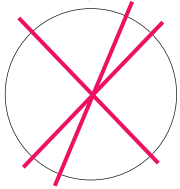

unendlich viele

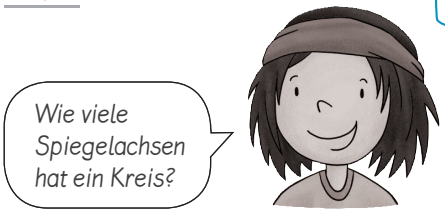

1 Zeichne die Spiegelbilder.

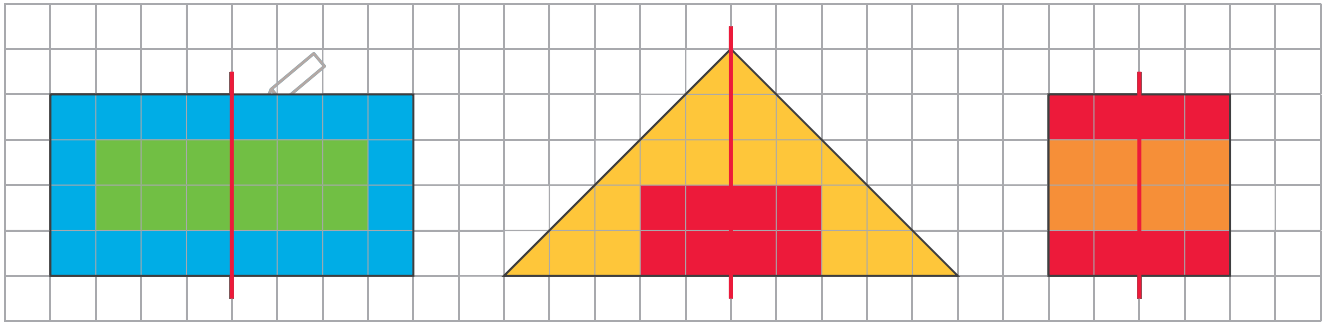

2

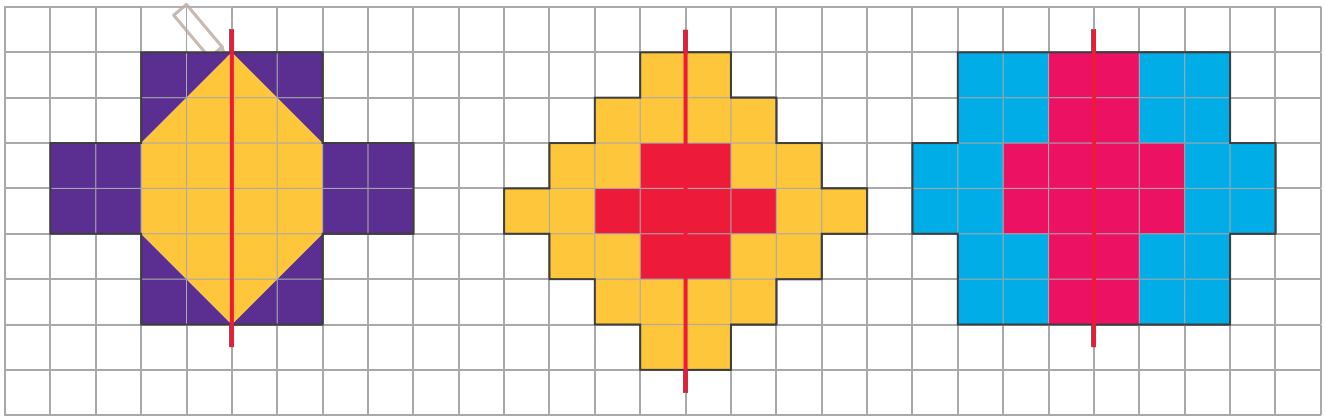

1 Zeichne die Spiegelbilder.

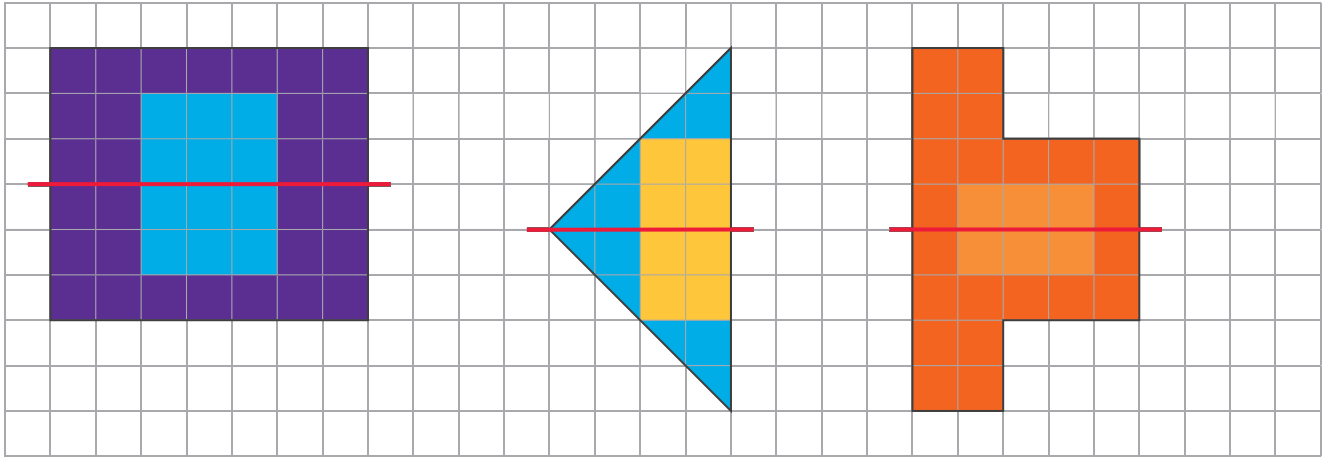

2

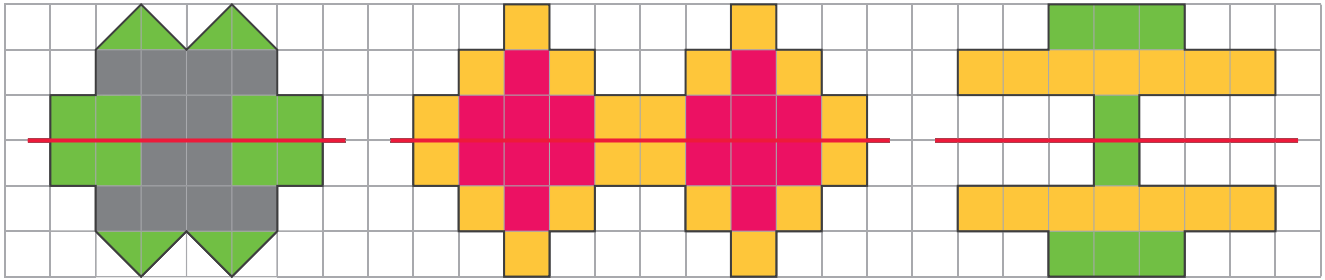

1

Spiegle zuerst an einer Achse.

Spiegle anschließend das gesamte Bild an der anderen Achse.

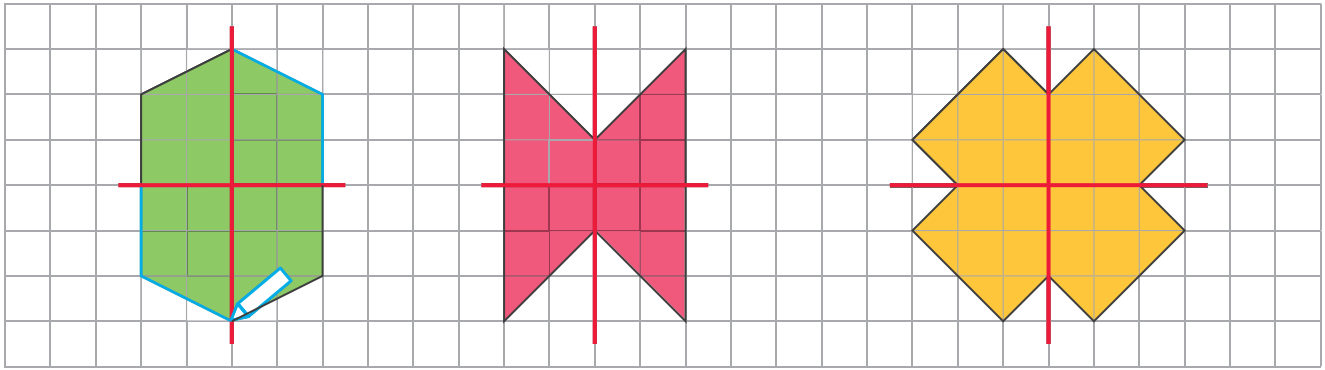

2

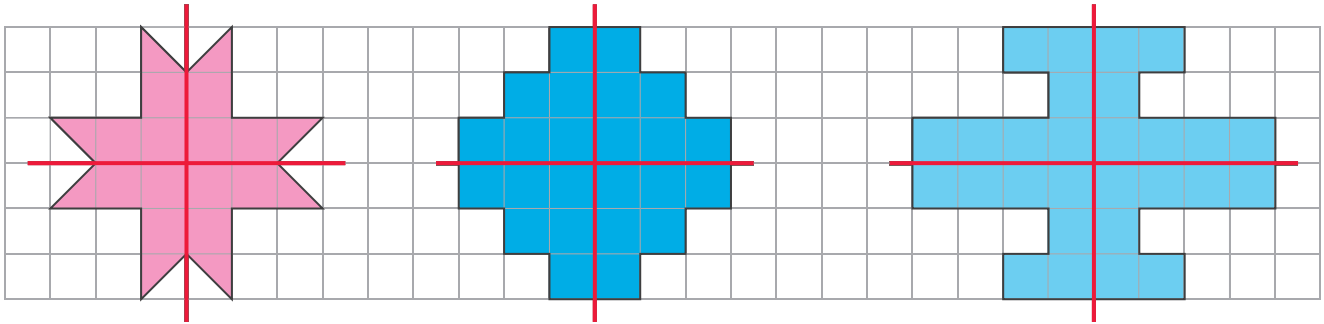

1 Zeichne die Spiegelbilder.

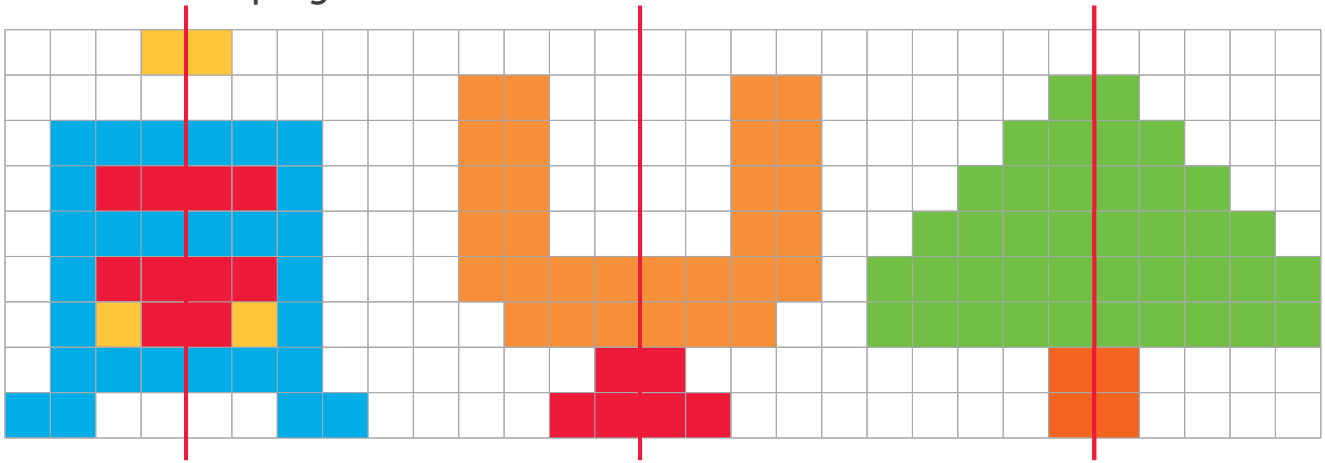

2

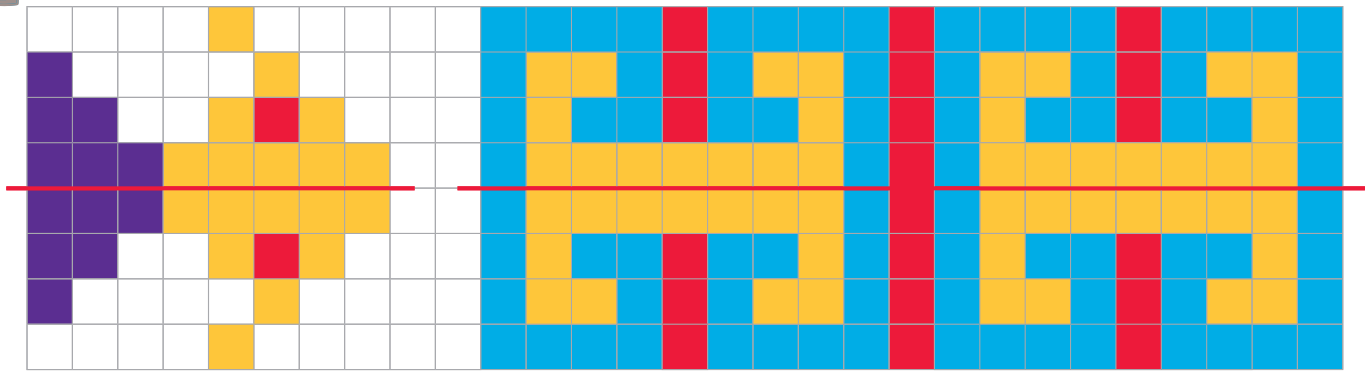

Test 4, S. 64

ICH MACHE MATHE GERNE!

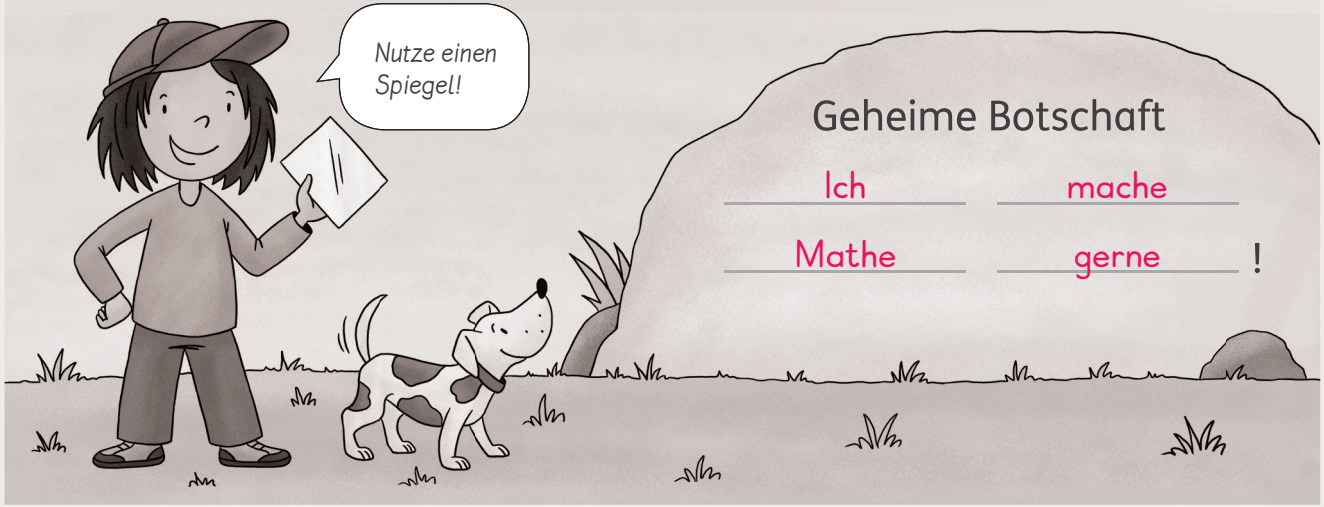

1 Male aus. Zähle.

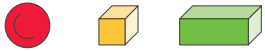

2 6 3

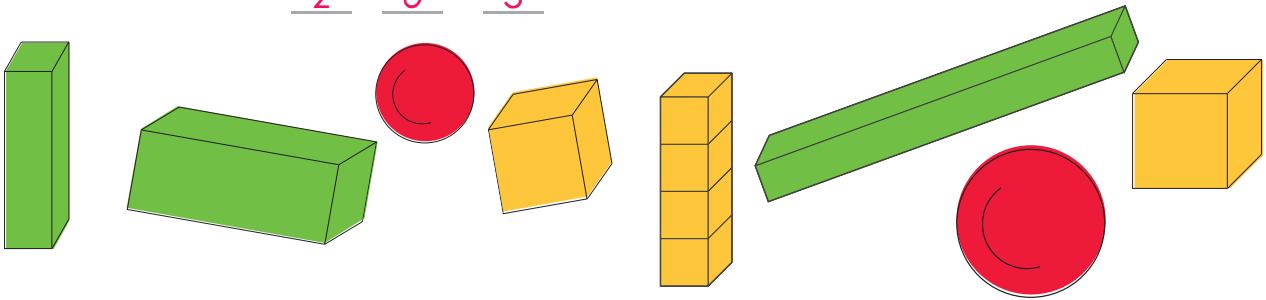

6

2 Male aus. Zähle.

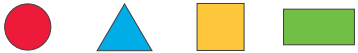

2 5 4 3

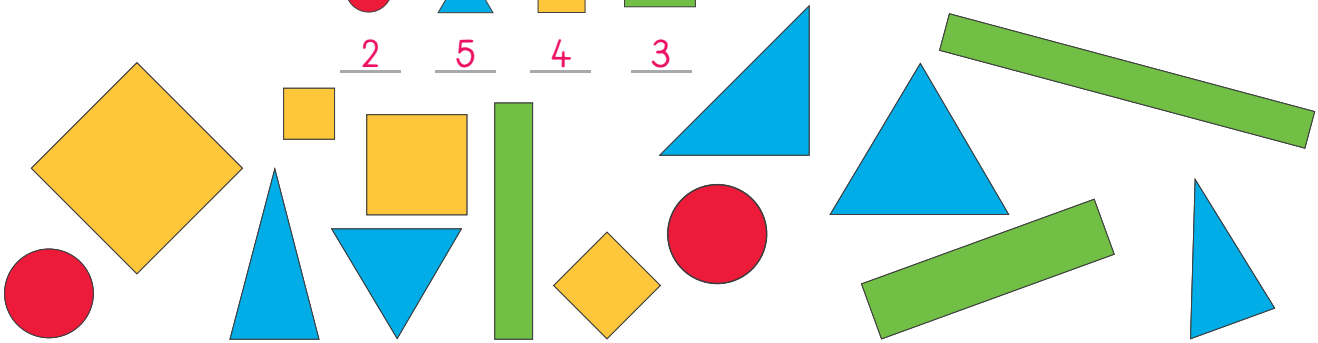

8

14

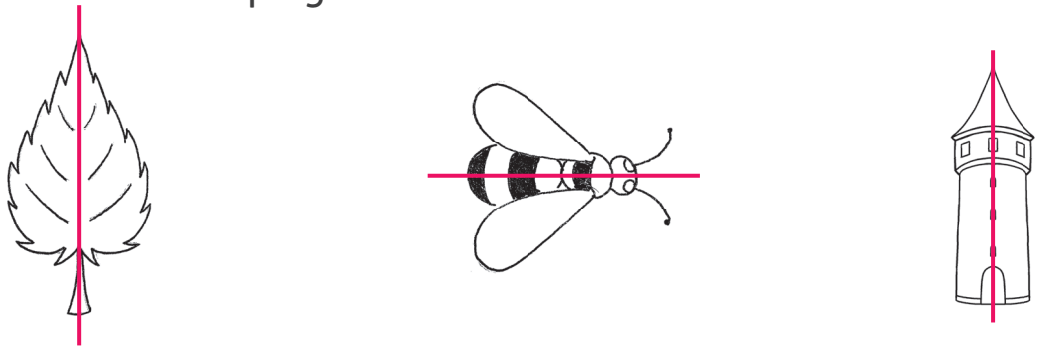

1 Zeichne die Spiegelachsen ein.

3

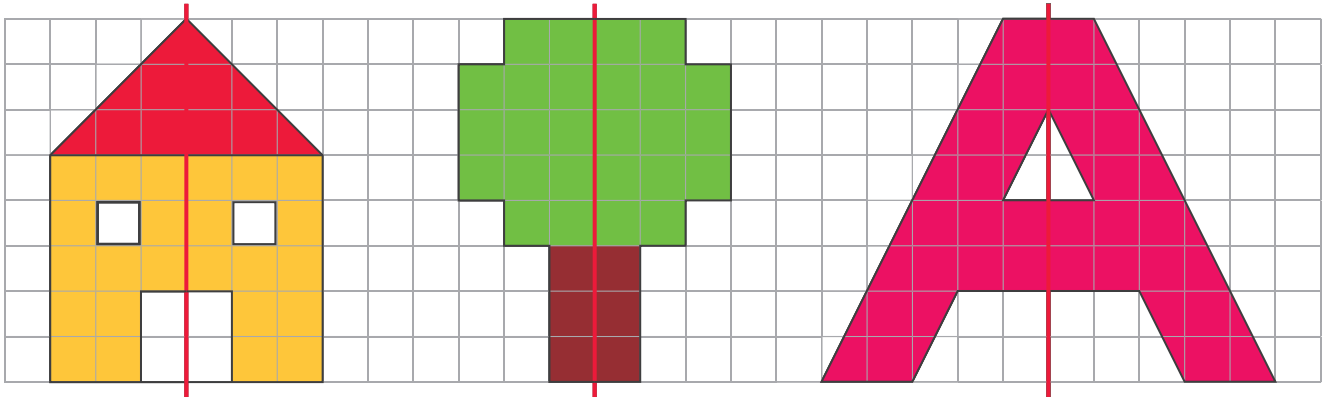

2 Zeichne die Spiegelbilder.

6

9

1

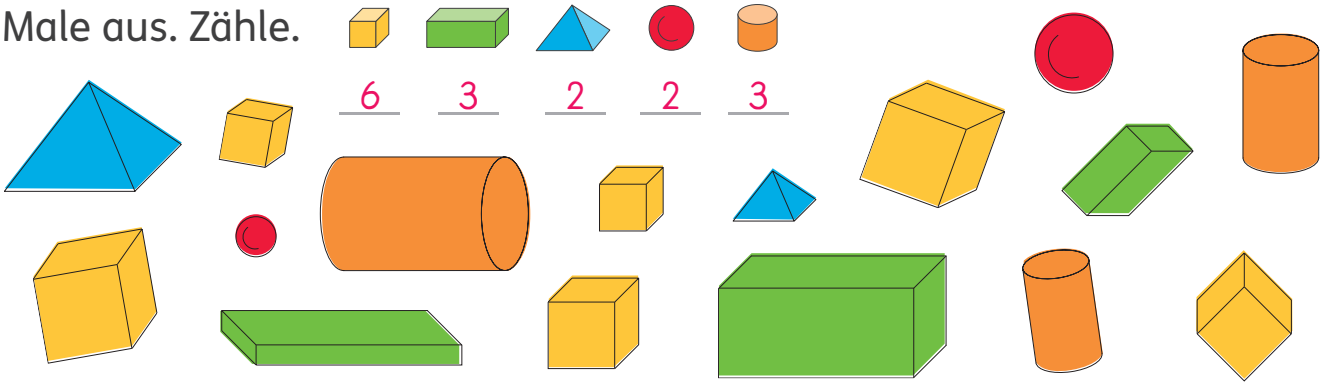

Male aus. Zähle.

6	3	2	2	3

10

2 Zeichne zu jedem Würfelgebäude einen Bauplan.

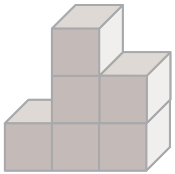

1	3	2

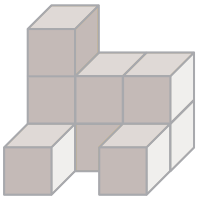

3	2	2
1		1

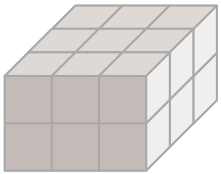

2	2	2
2	2	2
2	2	2

6

16 ☺ 😊 😐 ☹

1

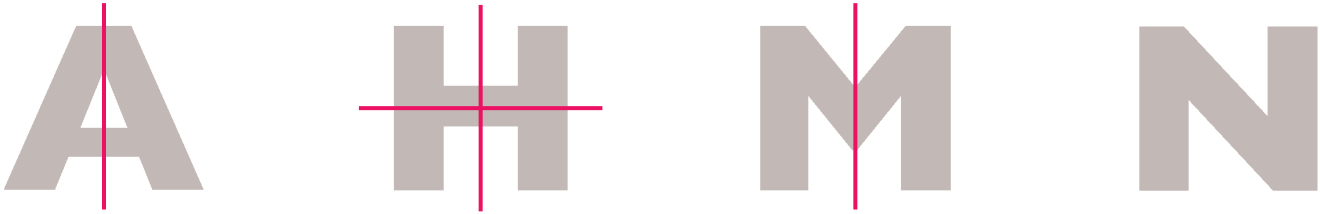

Zeichne die Spiegelachsen ein. Wie viele gibt es?

8 — A: 1 — H: 2 — M: 1 — N: 0

2

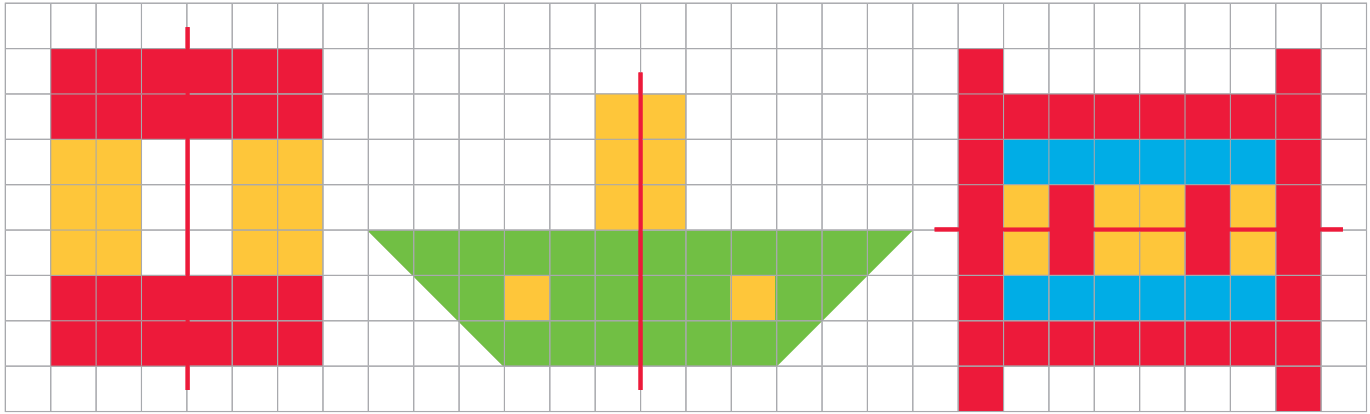

Zeichne die Spiegelbilder.

6

14 ☺ 😊 😐 ☹

Quellennachweis

Bietz, Christine, Oelerse Gem. Edemissen, **34.5**; Ernst Klett Verlag GmbH, Stuttgart (Klett Archiv), **2.3**; Fröhlich, Anke, Leipzig, **1.1; 1.2; 2.1; 2.2; 2.4; 2.7; 2.10; 3.1; 8.2; 8.5; 8.6; 9.1; 9.2; 11.1; 15.1; 17.1; 17.1; 17.2; 17.2; 19.1; 20.1; 20.2; 20.4; 20.6; 21.2; 24.2; 24.4; 25.1; 28.1; 29.1; 30.1; 30.2; 31.5; 31.7; 32.1; 33.1; 33.2; 33.3; 33.4; 33.5; 33.6; 33.7; 33.8; 34.6; 34.8; 34.9; 37.2; 41.1; 43.3; 43.7; 43.11; 43.12; 49.1; 52.1; 52.2; 52.3; 52.4; 52.7; 53.1; 53.4; 53.6; 53.7; 53.8; 55.10; 60.2; 62.3; 63.1; U1**; Fuhrmann, Gisela, Hannover, **4.1; 4.8; 4.11; 5.1; 5.23; 7.1; 7.2; 7.3; 7.4; 7.5; 7.6; 7.7; 7.8; 7.9; 8.3; 8.4; 8.7; 10.1; 11.2; 14.1; 15.2; 16.1; 16.2; 16.4; 16.5; 20.3; 20.5; 21.1; 21.3; 24.1; 24.3; 24.6; 24.7; 24.8; 24.10; 31.3; 31.4; 31.9; 31.12; 34.1; 34.2; 34.3; 34.4; 34.7; 34.11; 34.12; 35.1; 36.1; 36.6; 37.1; 42.1; 43.8; 43.9; 44.1; 45.1; 48.1; 48.2; 48.3; 52.5; 52.6; 52.8; 53.2; 53.5; 54.1; 55.1**; Greune, Mascha, München, **8.1**; Oser, Liliane, Hamburg, **8.8; 43.1; 43.6; 43.10**; Slawski, Wolfgang, Kiel, **5.2; 60.1; 60.3**

1. Auflage 1 5 4 3 2 1 | 26 25 24 23 22

Alle Drucke dieser Auflage sind unverändert und können im Unterricht nebeneinander verwendet werden.
Die letzte Zahl bezeichnet das Jahr des Druckes.
Das Werk und seine Teile sind urheberrechtlich geschützt. Das Gleiche gilt für die Software und das Begleitmaterial. Jede Nutzung in anderen als den gesetzlich zugelassenen oder in den Lizenzbestimmungen genannten Fällen bedarf der vorherigen schriftlichen Einwilligung des Verlages.
Hinweis § 60a UrhG: Weder das Werk noch seine Teile dürfen ohne eine solche Einwilligung eingescannt und/oder in ein Netzwerk eingestellt werden.
Dies gilt auch für Intranets von Schulen und sonstigen Bildungseinrichtungen. Fotomechanische, digitale oder andere Wiedergabeverfahren nur mit Genehmigung des Verlages.
Jede öffentliche Vorführung, Sendung oder sonstige gewerbliche Nutzung oder deren Duldung sowie Vervielfältigung (z.B. Kopieren, Herunterladen oder Streamen) und Verleih und Vermietung ist nur mit ausdrücklicher Genehmigung des Ernst Klett Verlages erlaubt.
Nutzungsvorbehalt: Die Nutzung für Text und Data Mining (§ 44b UrhG) ist vorbehalten. Dies betrifft nicht Text und Data Mining für Zwecke der wissenschaftlichen Forschung (§ 60d UrhG).
An verschiedenen Stellen dieses Werkes befinden sich Verweise (Links) auf Internet-Adressen. Haftungshinweis: Trotz sorgfältiger inhaltlicher Kontrolle wird die Haftung für die Inhalte der externen Seiten ausgeschlossen. Für den Inhalt dieser externen Seiten sind ausschließlich die Betreiber verantwortlich. Sollten Sie daher auf kostenpflichtige, illegale oder anstößige Inhalte treffen, so bedauern wir dies ausdrücklich und bitten Sie, uns umgehend per E-Mail an kundenservice@klett.de davon in Kenntnis zu setzen, damit bei der Nachproduktion der Verweis gelöscht wird.
Lehrmedien/Lehrprogramm nach § 14 JuSchG
).

© Ernst Klett Verlag GmbH, Stuttgart 2022. Alle Rechte vorbehalten. www.klett.de
Das vorliegende Material dient ausschließlich gemäß § 60b UrhG dem Einsatz im Unterricht an Schulen.

Autorin: Stefanie Erdmann, Hagen

Entstanden in Zusammenarbeit mit dem Projektteam des Verlages.

Externe Redaktion: Franziska Siebel, Seeheim-Jugenheim
Gestaltung: kognito – Visuelle Gestaltung GmbH, Berlin
Titelbild: Anke Fröhlich, Leipzig
Satz: Satzkiste, Stuttgart
Druck: oeding print GmbH, Braunschweig

Printed in Germany
ISBN 978-3-12-162098-2

9 783121 620982

Dieses Anoki-Übungsheft bietet

- ansprechende Förderung der Auge-Hand-Koordination,
- selbstständiges Bearbeiten aller geometrischen Lerninhalte der ersten und zweiten Klasse,
- Übungen zu: zeichnen, spiegeln, Eigenschaften beschreiben.

Passend zu diesem Heft

- Richtig rechnen 1 (978-3-12-162084-5)
- Richtig rechnen 2 (978-3-12-162086-9)
- Sachrechnen 1/2(978-3-12-162092-0)

Anokis Welt im Überblick

- Deutsch | Richtig schreiben
- Deutsch | Anfangsunterricht
- Deutsch | Texte schreiben
- Deutsch | Lesen
- Mathematik
- Sachunterricht
- Englisch

Mein Anoki-Übungsheft – ideal zum selbstständigen Trainieren!

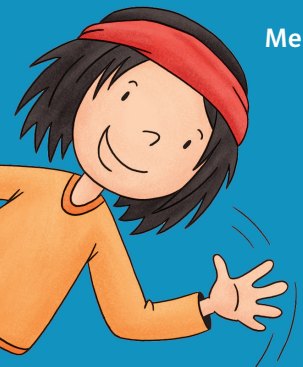

ISBN 978-3-12-**162098**-2

9 783121 620982