Uhrzeiten

1

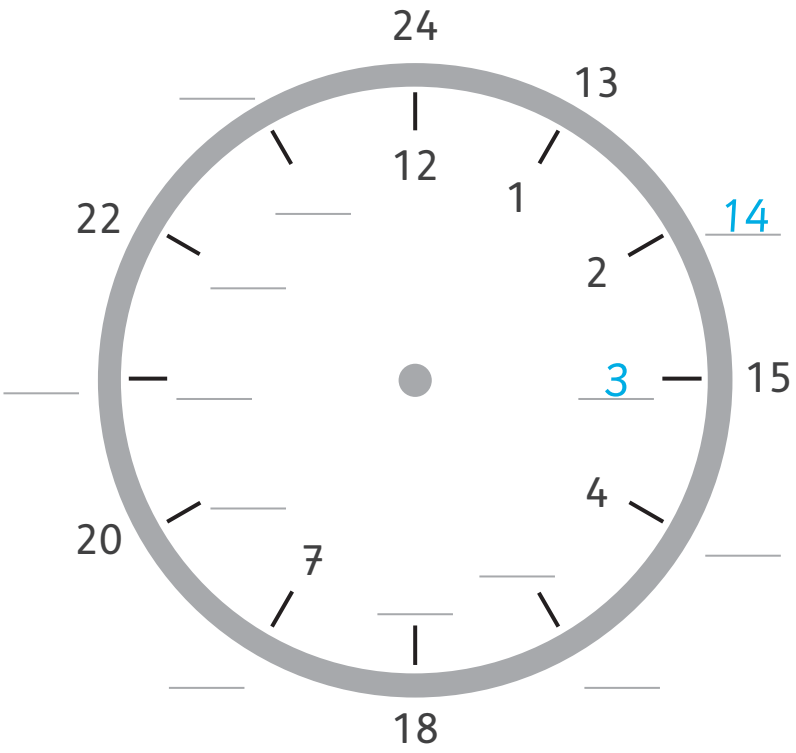

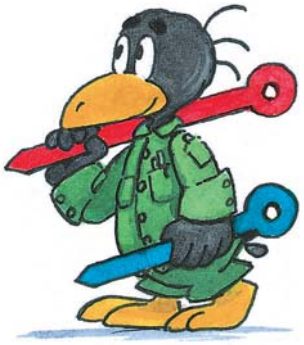

Ergänze die fehlenden Uhrzeiten.

2 Zeichne die Zeiger ein.

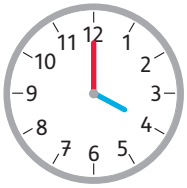

4 Uhr

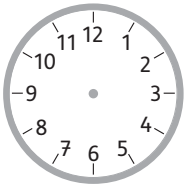

9 Uhr

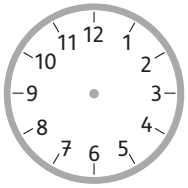

3 Uhr

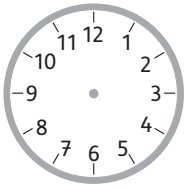

11 Uhr

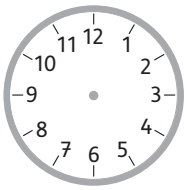

16 Uhr

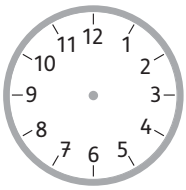

21 Uhr

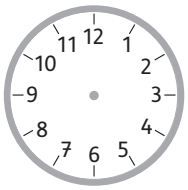

18 Uhr

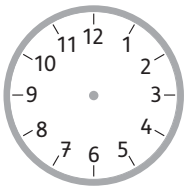

14 Uhr